The University of the State of New York

REGENTS HIGH SCHOOL EXAMINATION

MATHEMATICS B

Thursday, January 29, 2004 — 9:15 a.m. to 12:15 p.m., only

Print Your Name:

Print Your School's Name:

Print your name and the name of your school in the boxes above. Then turn to the last page of this booklet, which is the answer sheet for Part I. Fold the last page along the perforations and, slowly and carefully, tear off the answer sheet. Then fill in the heading of your answer sheet.

Scrap paper is not permitted for any part of this examination, but you may use the blank spaces in this booklet as scrap paper. A perforated sheet of scrap graph paper is provided at the end of this booklet for any question for which graphing may be helpful but is not required. Any work done on this sheet of scrap graph paper will *not* be scored. Write all your work in pen, except graphs and drawings, which should be done in pencil.

This examination has four parts, with a total of 34 questions. You must answer all questions in this examination. Write your answers to the Part I multiple-choice questions on the separate answer sheet. Write your answers to the questions in Parts II, III, and IV directly in this booklet. Clearly indicate the necessary steps, including appropriate formula substitutions, diagrams, graphs, charts, etc. The formulas that you may need to answer some questions in this examination are found on page 19.

When you have completed the examination, you must sign the statement printed at the end of the answer sheet, indicating that you had no unlawful knowledge of the questions or answers prior to the examination and that you have neither given nor received assistance in answering any of the questions during the examination. Your answer sheet cannot be accepted if you fail to sign this declaration.

Notice. . .

A graphing calculator, a straightedge (ruler), and a compass must be available for your use while taking this examination.

DO NOT OPEN THIS EXAMINATION BOOKLET UNTIL THE SIGNAL IS GIVEN.

Part I

Answer all questions in this part. Each correct answer will receive 2 credits. No partial credit will be allowed. For each question, write on the separate answer sheet the numeral preceding the word or expression that best completes the statement or answers the question. [40]

Use this space for computations.

1 The expression $\cos 40° \cos 10° + \sin 40° \sin 10°$ is equivalent to

(1) $\cos 30°$
(2) $\cos 50°$
(3) $\sin 30°$
(4) $\sin 50°$

2 The expression $\frac{\sec \theta}{\csc \theta}$ is equivalent to

(1) $\sin \theta$
(2) $\cos \theta$
(3) $\frac{\sin \theta}{\cos \theta}$
(4) $\frac{\cos \theta}{\sin \theta}$

3

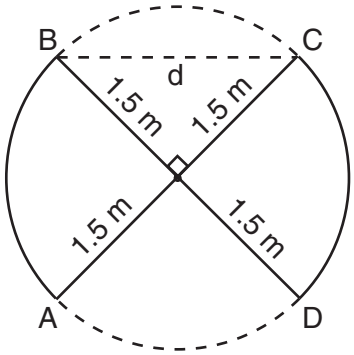

An overhead view of a revolving door is shown in the accompanying diagram. Each panel is 1.5 meters wide.

What is the approximate width of d, the opening from B to C?

(1) 1.50 m
(2) 1.73 m
(3) 3.00 m
(4) 2.12 m

4 What is a positive value of x for which $9^{-\cos x} = \frac{1}{3}$?

(1) 30°
(2) 45°
(3) 60°
(4) 90°

Use this space for computations.

5 The expression $\frac{7}{2-\sqrt{3}}$ is equivalent to

(1) $14 - 7\sqrt{3}$

(2) $14 + 7\sqrt{3}$

(3) $\frac{2+\sqrt{3}}{7}$

(4) $\frac{14+\sqrt{3}}{7}$

6 Jean's scores on five mathematics tests were 98, 97, 99, 98, and 96. Her scores on five English tests were 78, 84, 95, 72, and 79. Which statement is true about the standard deviations for the scores?

(1) The standard deviation for the English scores is greater than the standard deviation for the math scores.
(2) The standard deviation for the math scores is greater than the standard deviation for the English scores.
(3) The standard deviations for both sets of scores are equal.
(4) More information is needed to determine the relationship between the standard deviations.

7 In $\triangle ABC$, $a = 19$, $c = 10$, and $m\angle A = 111$. Which statement can be used to find the value of $\angle C$?

(1) $\sin C = \frac{10}{19}$

(2) $\sin C = \frac{19 \sin 69°}{10}$

(3) $\sin C = \frac{10 \sin 21°}{19}$

(4) $\sin C = \frac{10 \sin 69°}{19}$

8 If $f(x) = \frac{2}{x+3}$ and $g(x) = \frac{1}{x}$, then $(g \circ f)(x)$ is equal to

(1) $\frac{1+3x}{2x}$

(2) $\frac{2x}{1+3x}$

(3) $\frac{x+3}{2}$

(4) $\frac{x+3}{2x}$

Use this space for computations.

9 If $\log x = a$, $\log y = b$, and $\log z = c$, then $\log \frac{x^2y}{\sqrt{z}}$ is equivalent to

(1) $42a + b + \frac{1}{2}c$
(2) $2ab - \frac{1}{2}c$
(3) $a^2 + b - \frac{1}{2}c$
(4) $2a + b - \frac{1}{2}c$

10

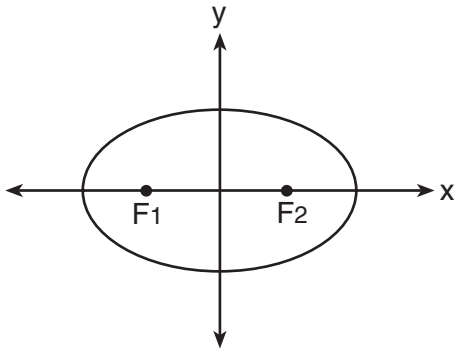

The accompanying diagram shows the elliptical orbit of a planet. The foci of the elliptical orbit are F_1 and F_2.

If a, b, and c are all positive and $a \neq b \neq c$, which equation could represent the path of the planet?

(1) $ax^2 - by^2 = c^2$
(2) $ax^2 + by^2 = c^2$
(3) $y = ax^2 + c^2$
(4) $x^2 + y^2 = c^2$

11 Battery lifetime is normally distributed for large samples. The mean lifetime is 500 days and the standard deviation is 61 days. Approximately what percent of batteries have lifetimes *longer than* 561 days?

(1) 16%
(2) 34%
(3) 68%
(4) 84%

12 The expression $\log_3 (8 - x)$ is defined for all values of x such that

(1) $x > 8$
(2) $x \geq 8$
(3) $x < 8$
(4) $x \leq 8$

Use this space for computations.

13 The expression $b^{-\frac{3}{2}}$, $b > 0$, is equivalent to

(1) $\dfrac{1}{\left(\sqrt[3]{b}\right)^2}$

(2) $\dfrac{1}{\left(\sqrt{b}\right)^3}$

(3) $-\left(\sqrt{b}\right)^3$

(4) $\left(\sqrt[3]{b}\right)^2$

14

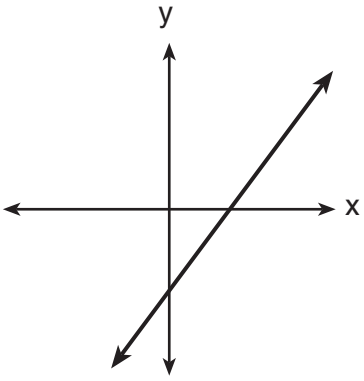

The graph below represents f(x).

Which graph best represents $|f(x)|$?

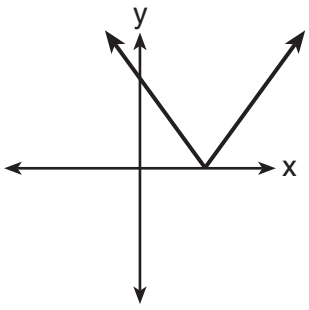

(1)

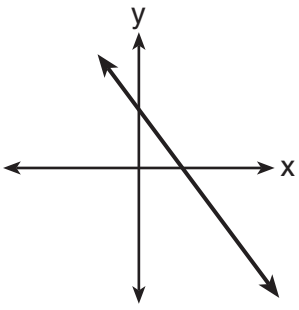

(3)

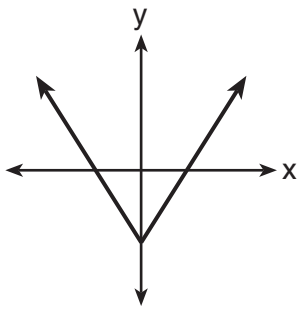

(2)

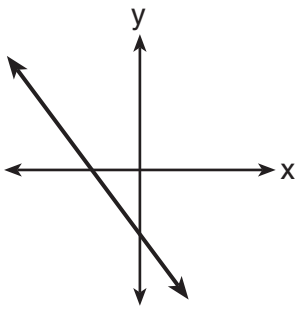

(4)

Use this space for computations.

15 If $f(x) = x^3 - 2x^2$, then $f(i)$ is equivalent to

(1) $-2 + i$
(2) $-2 - i$
(3) $2 + i$
(4) $2 - i$

16 Which statement must be true if a parabola represented by the equation $y = ax^2 + bx + c$ does *not* intersect the x-axis?

(1) $b^2 - 4ac = 0$
(2) $b^2 - 4ac < 0$
(3) $b^2 - 4ac > 0$, and $b^2 - 4ac$ is a perfect square.
(4) $b^2 - 4ac > 0$, and $b^2 - 4ac$ is not a perfect square.

17 A garden in the shape of an equilateral triangle has sides whose lengths are 10 meters. What is the area of the garden?

(1) $25\ \text{m}^2$
(2) $25\sqrt{3}\ \text{m}^2$
(3) $50\ \text{m}^2$
(4) $50\sqrt{3}\ \text{m}^2$

18 If x is an acute angle and $\sin x = \frac{12}{13}$, then $\cos 2x$ equals

(1) $\frac{25}{169}$
(2) $\frac{119}{169}$
(3) $-\frac{25}{169}$
(4) $-\frac{119}{169}$

19 What is the axis of symmetry of the graph of the equation $x = y^2$?

(1) x-axis
(2) y-axis
(3) line $y = x$
(4) line $y = -x$

Use this space for computations.

20 The cells of a particular organism increase logarithmically. If g represents cell growth and h represents time, in hours, which graph best represents the growth pattern of the cells of this organism?

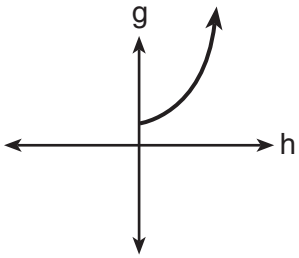

(1)

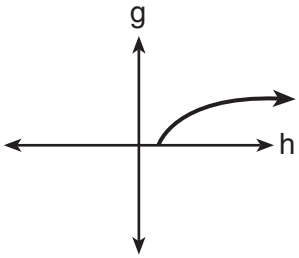

(3)

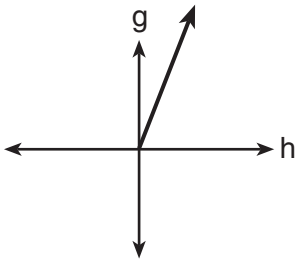

(2)

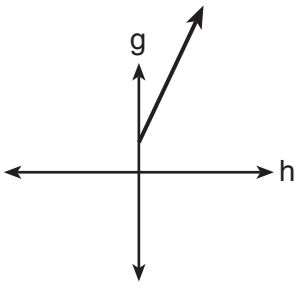

(4)

Part II

Answer all questions in this part. Each correct answer will receive 2 credits. Clearly indicate the necessary steps, including appropriate formula substitutions, diagrams, graphs, charts, etc. For all questions in this part, a correct numerical answer with no work shown will receive only 1 credit. [12]

21

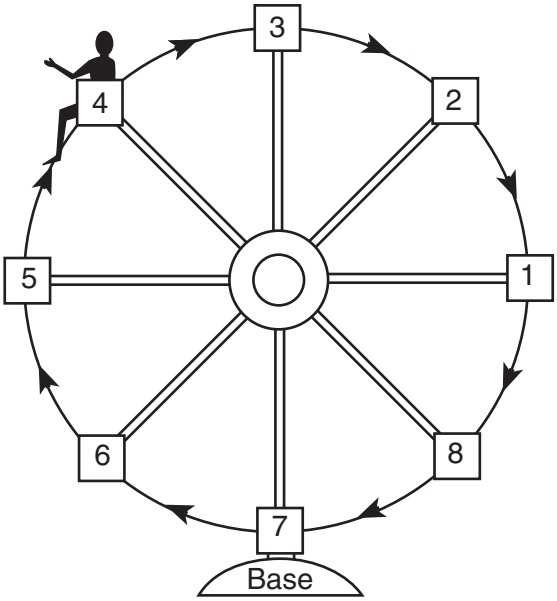

Kristine is riding in car 4 of the Ferris wheel represented in the accompanying diagram. The Ferris wheel is rotating in the direction indicated by the arrows. The eight cars are equally spaced around the circular wheel. Express, in radians, the measure of the *smallest* angle through which she will travel to reach the bottom of the Ferris wheel.

22

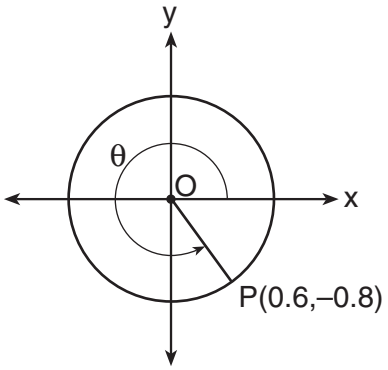

In the accompanying diagram, point $P(0.6,-0.8)$ is on unit circle O. What is the value of θ, to the *nearest degree*?

23 A pulley that has a diameter of 8 inches is belted to a pulley that has a diameter of 12 inches. The 8-inch-diameter pulley is running at 1,548 revolutions per minute. If the speeds of the pulleys vary inversely to their diameters, how many revolutions per minute does the larger pulley make?

24 When a current, I, flows through a given electrical circuit, the power, W, of the circuit can be determined by the formula $W = 120I - 12I^2$. What amount of current, I, supplies the maximum power, W?

25 The brightness of the star MIRA over time is given by the equation $y = 2 \sin \frac{\pi}{4}x + 6$, where x represents time and y represents brightness. What is the period of this function, in radian measure?

26 A landscape designer is designing a triangular garden with two sides that are 4 feet and 6 feet, respectively. The angle opposite the 4-foot side is 30°. How many distinct triangular gardens can the designer make using these measurements?

Part III

Answer all questions in this part. Each correct answer will receive 4 credits. Clearly indicate the necessary steps, including appropriate formula substitutions, diagrams, graphs, charts, etc. For all questions in this part, a correct numerical answer with no work shown will receive only 1 credit. [24]

27 Solve algebraically: $\sqrt{x + 5} + 1 = x$

28 A board game has a spinner on a circle that has five equal sectors, numbered 1, 2, 3, 4, and 5, respectively. If a player has four spins, find the probability that the player spins an even number *no more than* two times on those four spins.

29 The equation for radioactive decay is $p = (0.5)^{\frac{t}{H}}$, where p is the part of a substance with half-life H remaining radioactive after a period of time, t.

A given substance has a half-life of 6,000 years. After t years, one-fifth of the original sample remains radioactive. Find t, to the *nearest thousand years*.

30 One force of 20 pounds and one force of 15 pounds act on a body at the same point so that the resultant force is 19 pounds. Find, to the *nearest degree*, the angle between the two original forces.

31

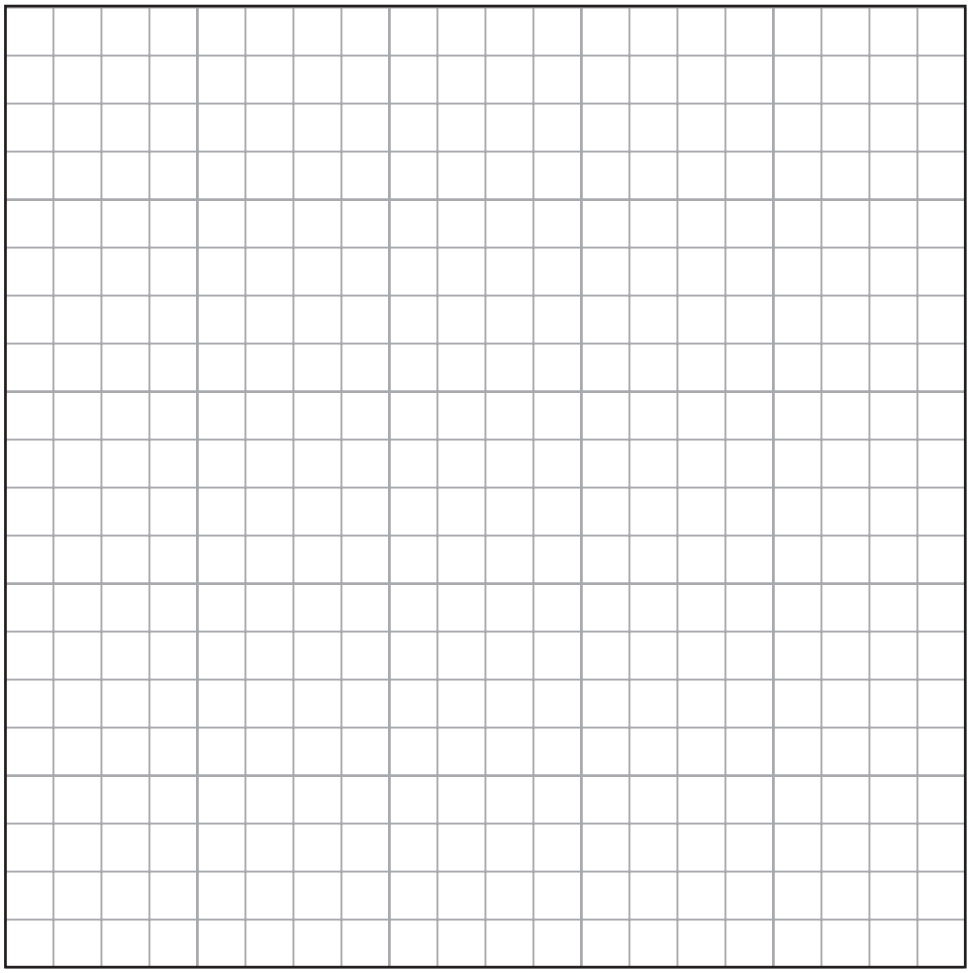

An acorn falls from the branch of a tree to the ground 25 feet below. The distance, S, the acorn is from the ground as it falls is represented by the equation $S(t) = -16t^2 + 25$, where t represents time, in seconds. Sketch a graph of this situation on the accompanying grid.

Calculate, to the *nearest hundredth of a second,* the time the acorn will take to reach the ground.

32

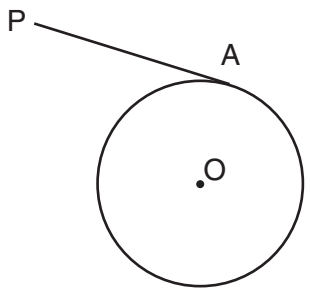

In the accompanying diagram of circle O, $\overline{PA}$ is drawn tangent to the circle at A. Place B on $\overline{PA}$ anywhere between P and A and draw $\overline{OA}$, $\overline{OP}$, and $\overline{OB}$. Prove that $\overline{OB}$ is *not* perpendicular to $\overline{PA}$.

Part IV

Answer all questions in this part. Each correct answer will receive 6 credits. Clearly indicate the necessary steps, including appropriate formula substitutions, diagrams, graphs, charts, etc. For all questions in this part, a correct numerical answer with no work shown will receive only 1 credit. [12]

33 The accompanying table shows the average salary of baseball players since 1984. Using the data in the table, create a scatter plot on the grid on the next page and state the exponential regression equation with the coefficient and base rounded to the *nearest hundredth*.

Using your written regression equation, estimate the salary of a baseball player in the year 2005, to the *nearest thousand dollars*.

Baseball Players' Salaries

Numbers of Years Since 1984	**Average Salary** (thousands of dollars)
0	290
1	320
2	400
3	495
4	600
5	700
6	820
7	1,000
8	1,250
9	1,580

Question 33 continued

34 Express in simplest form: $\frac{4x + 8}{x + 1} \cdot \frac{2 - x}{3x - 15} \div \frac{x^2 - 4}{2x^2 - 8x - 10}$

Formulas

Area of Triangle

$K = \frac{1}{2}ab \sin C$

Law of Cosines

$a^2 = b^2 + c^2 - 2bc \cos A$

Functions of the Sum of Two Angles

$\sin (A + B) = \sin A \cos B + \cos A \sin B$
$\cos (A + B) = \cos A \cos B - \sin A \sin B$

Functions of the Double Angle

$\sin 2A = 2 \sin A \cos A$
$\cos 2A = \cos^2 A - \sin^2 A$
$\cos 2A = 2 \cos^2 A - 1$
$\cos 2A = 1 - 2 \sin^2 A$

Functions of the Difference of Two Angles

$\sin (A - B) = \sin A \cos B - \cos A \sin B$
$\cos (A - B) = \cos A \cos B + \sin A \sin B$

Functions of the Half Angle

$$\sin \tfrac{1}{2}A = \pm\sqrt{\frac{1-\cos A}{2}}$$

$$\cos \tfrac{1}{2}A = \pm\sqrt{\frac{1+\cos A}{2}}$$

Law of Sines

$$\frac{a}{\sin A} = \frac{b}{\sin B} = \frac{c}{\sin C}$$

Normal Curve

Standard Deviation

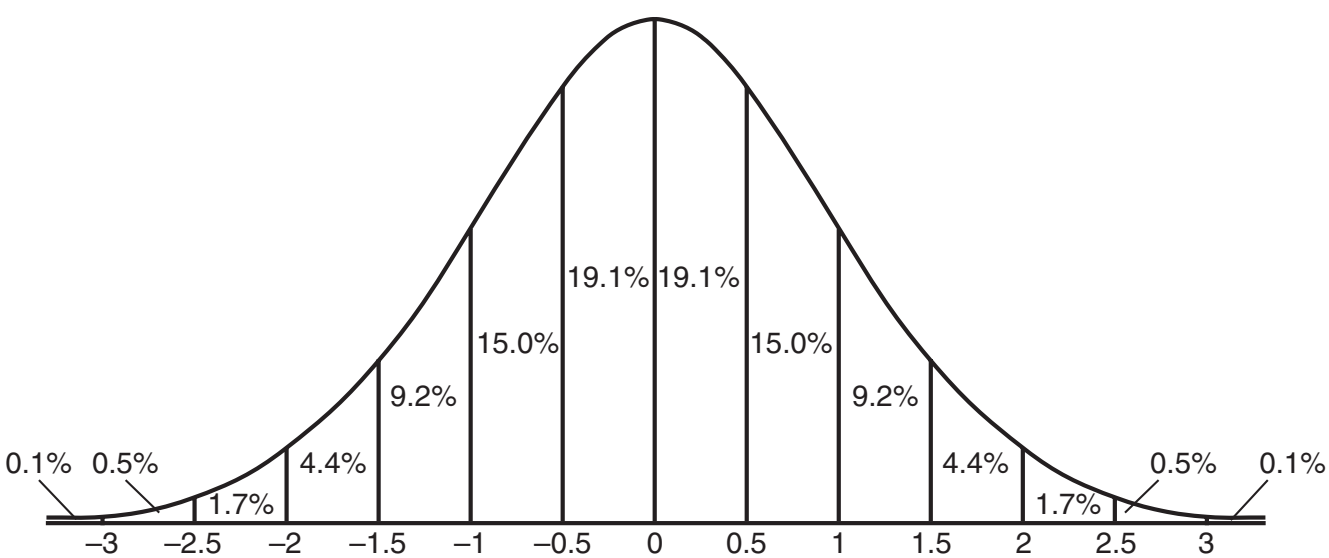

Tear Here

Scrap Graph Paper — This sheet will *not* be scored.

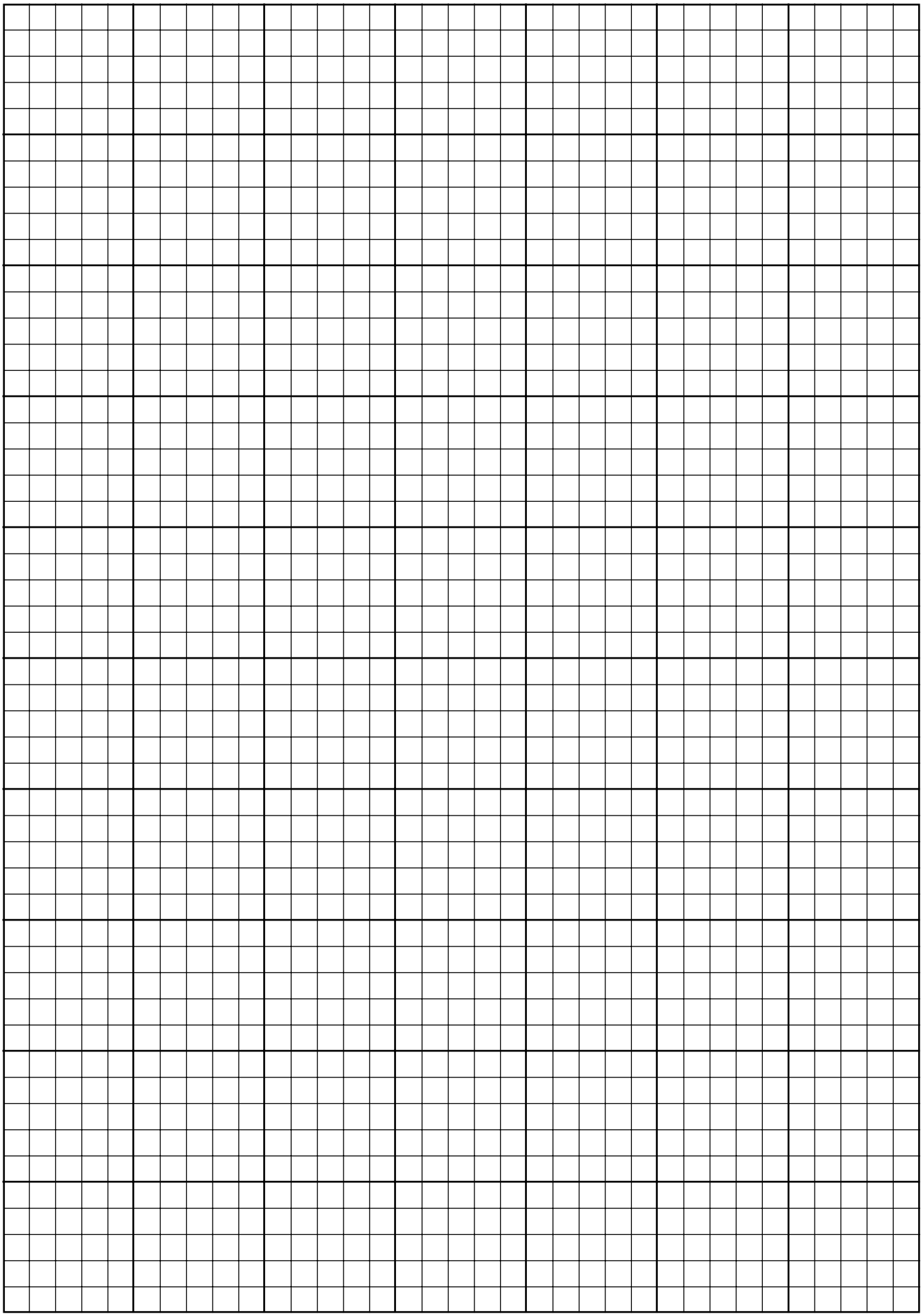

Tear Here

Scrap Graph Paper — This sheet will *not* be scored.

Tear Here

Tear Here

Tear Here

The University of the State of New York

REGENTS HIGH SCHOOL EXAMINATION

MATHEMATICS B

Thursday, January 29, 2004 — 9:15 a.m. to 12:15 p.m., only

ANSWER SHEET

Student ..... Sex: ☐ Male ☐ Female Grade .....

Teacher ..... School .....

Your answers to Part I should be recorded on this answer sheet.

Part I

Answer all 20 questions in this part.

1	6	11	16 .....
2	7	12	17 .....
3	8	13	18 .....
4	9	14	19 .....
5	10	15	20 .....

Your answers for Parts II, III, and IV should be written in the test booklet.

The declaration below should be signed when you have completed the examination.

I do hereby affirm, at the close of this examination, that I had no unlawful knowledge of the questions or answers prior to the examination and that I have neither given nor received assistance in answering any of the questions during the examination.

_____

Signature

Tear Here

MATHEMATICS B			
Question	Maximum Credit	Credits Earned	Rater's/Scorer's Initials
Part I 1–20	40		
Part II 21	2		
22	2		
23	2		
24	2		
25	2		
26	2		
Part III 27	4		
28	4		
29	4		
30	4		
31	4		
32	4		
Part IV 33	6		
34	6		
Maximum Total	88		
		Total Raw Score	Checked by

Rater's/Scorer's Name (minimum of three)

Scaled Score

Notes to raters. . .

- **Each paper should be scored by a minimum of three raters.**
- **The table for converting the total raw score to the scaled score is provided in the scoring key for this examination.**
- **The scaled score is the student's final examination score.**

Tear Here

Tear Here