# New York State Testing Program

## Mathematics Test
## Book 1

Grade 3

March 3–7, 2008

20290

CTB
McGraw-Hill

Developed and published by CTB/McGraw-Hill LLC, a subsidiary of The McGraw-Hill Companies, Inc., 20 Ryan Ranch Road, Monterey, California 93940-5703. Copyright © 2008 by New York State Education Department. All rights reserved. No part of this publication may be reproduced or distributed in any form or by any means, or stored in a database or retrieval system, without the prior written permission of New York State Education Department.

# Book 1

## Tips for taking the test

Here are some suggestions to help you do your best:

- Be sure to read carefully all the directions in the test book.
- Read each question carefully and think about the answer before choosing your response.

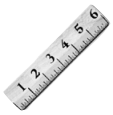

This picture means that you will use your ruler.

## Sample A

$$\begin{array}{r} 227 \\ +\ 14 \\ \hline \end{array}$$

**A** 311

**B** 241

**C** 231

**D** 232

## Sample B

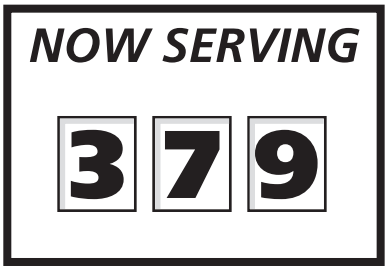


What number will be served next?

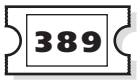


**A**

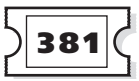


**B**

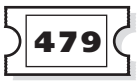


**C**

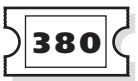


**D**

***Go On***



■ SECURE MATERIAL ■
Do not reproduce. Do not discuss contents until end of designated makeup schedule.

## Sample C

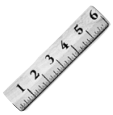

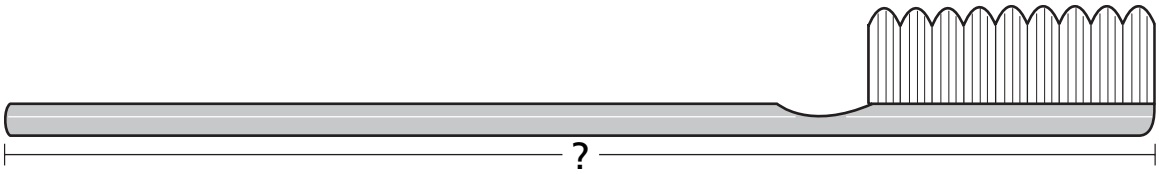

Use your ruler to help you solve this problem.

How many inches long is the toothbrush shown below?

**A** $4\frac{1}{2}$

**B** 5

**C** $5\frac{1}{2}$

**D** 6

**STOP**

■ SECURE MATERIAL ■
Do not reproduce. Do not discuss contents until end of designated makeup schedule.

**1** What number is the same as eight hundred four?

**A** 84

**B** 804

**C** 840

**D** 8,004

**2** 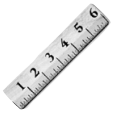 Use your ruler to help you solve this problem.

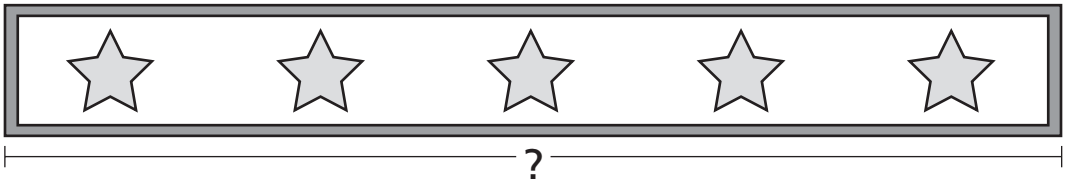

The drawing below shows the bookmark Becky bought.

How many inches long is Becky's bookmark?

**A** $4\frac{1}{2}$

**B** 5

**C** $5\frac{1}{2}$

**D** 6

***Go On***

**3** Ms. Nakata spends $0.70 at the store. Which group of coins shows exactly $0.70 ?

**A**

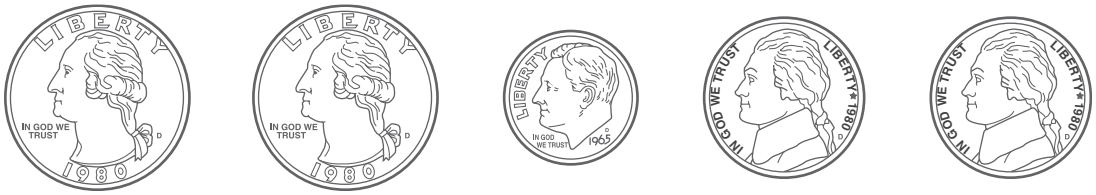


**B**

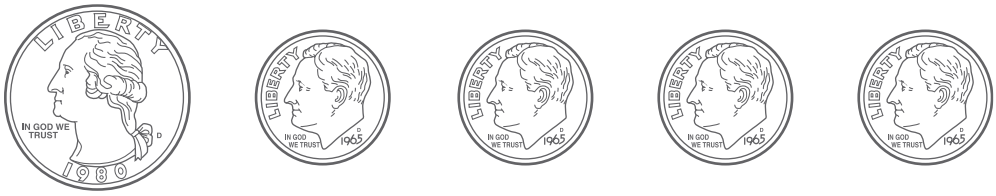


**C**

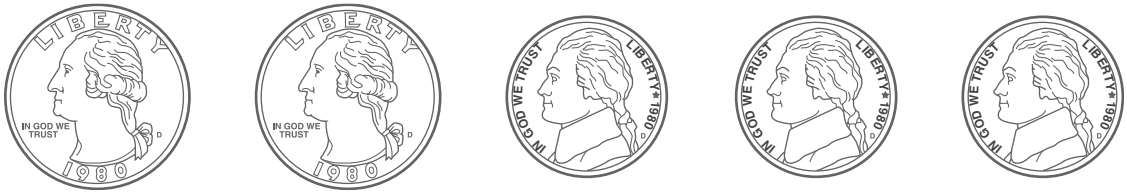


**D**

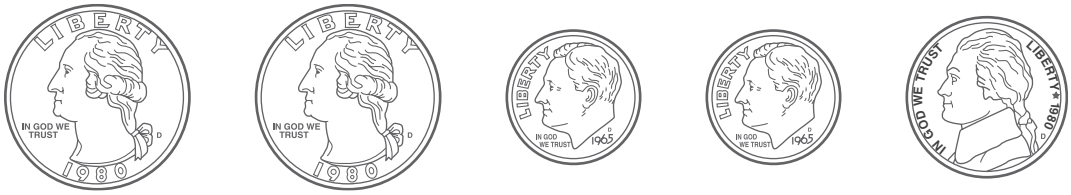


***Go On***



■ **SECURE MATERIAL** ■
**Do not reproduce. Do not discuss contents until end of designated makeup schedule.**

**4** What number belongs on the line below to make the number sentence correct?

$$6 + 4 + 5 = 4 + \_\_\_\_\_ + 6$$

**A** 4

**B** 5

**C** 10

**D** 15

**5** An elephant ate 345 pounds of food on Saturday and 263 pounds of food on Sunday. What is the total amount of food the elephant ate during those two days?

**A** 508 pounds

**B** 598 pounds

**C** 608 pounds

**D** 609 pounds

**6** David has an odd number of comic books. Which number could be the number of comic books David has?

**A** 16

**B** 23

**C** 38

**D** 40

***Go On***

**7** Which shape shows a correct line of symmetry?

**A**

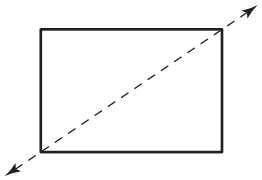

**B**

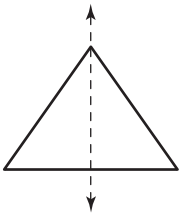

**C**

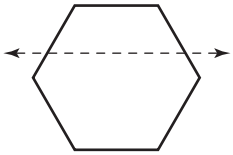

**D**

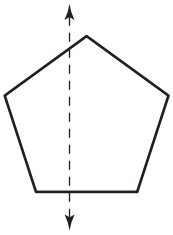

***Go On***



■ **SECURE MATERIAL** ■
**Do not reproduce. Do not discuss contents until end of designated makeup schedule.**

**8**

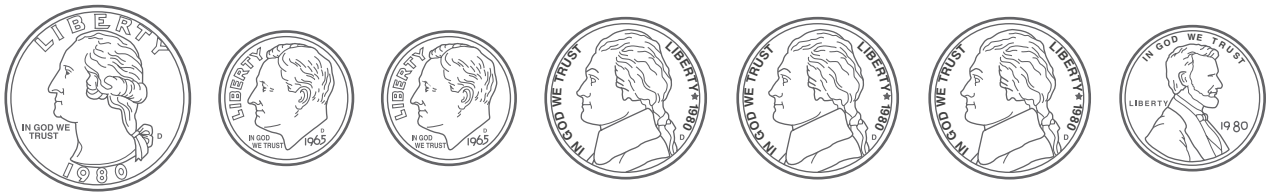

Tanya bought supplies at the school store. She received the coins below in change.

How much money did Tanya receive?

**A** $0.51

**B** $0.56

**C** $0.61

**D** $0.66

**9** Jerome wrote the number sentence below.

$$4 \times 8 = 8 \times \_\_\_\_$$

What number belongs on the line to make the number sentence correct?

**A** 4

**B** 8

**C** 12

**D** 32

***Go On***

**10**

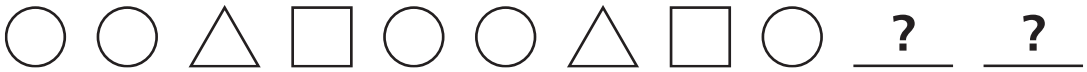

Darnell drew the pattern below.

What are the next two shapes in Darnell's pattern?

**A** 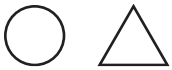

**B** 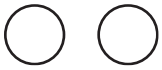

**C** 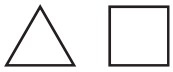

**D** 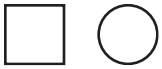

**11** The Green Tree Nursery planted lemon trees. They planted 4 rows of lemon trees with 7 trees in each row. What is the total number of lemon trees the Green Tree Nursery planted?

**A** 11

**B** 21

**C** 28

**D** 32

***Go On***



■ **SECURE MATERIAL** ■
**Do not reproduce. Do not discuss contents until end of designated makeup schedule.**

**12** Mr. Robbins is making a sign for the front of the school. He places the digits shown below on the sign.

7 , 5 , 9

What is the **largest** number that Mr. Robbins can make using these three digits?

**A** 795

**B** 957

**C** 975

**D** 759

**13**

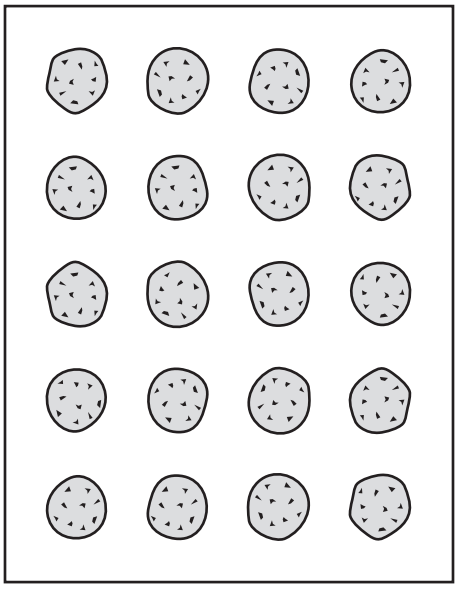

Anita bakes the cookies shown in the diagram below.

Which expression can be used to find the number of cookies Anita bakes?

**A** $4 + 4$

**B** $5 \times 4$

**C** $4 + 5$

**D** $5 \times 5$

***Go On***

**14** Which figure is $\frac{1}{3}$ shaded?

**A**

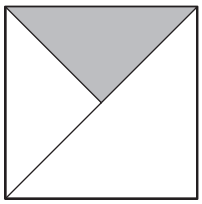

**B**

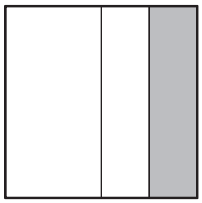

**C**

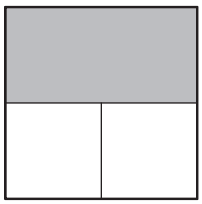

**D**

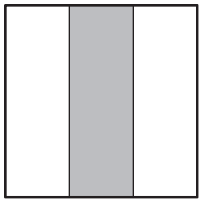

***Go On***



■ **SECURE MATERIAL** ■
**Do not reproduce. Do not discuss contents until end of designated makeup schedule.**

**15**

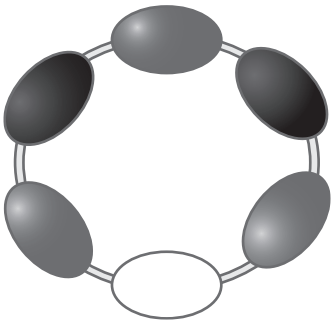

Nicole uses beads to make the bracelet shown in the diagram below.

What fraction of the total number of beads is white?

**A** $\frac{1}{2}$

**B** $\frac{1}{3}$

**C** $\frac{1}{5}$

**D** $\frac{1}{6}$

**16** José measured the front door of his house. Which measure is **most likely** the height of the door?

**A** 8 feet

**B** 8 yards

**C** 8 inches

**D** 8 quarts

***Go On***

**17** Which set has shapes with the same number of angles?

**A**

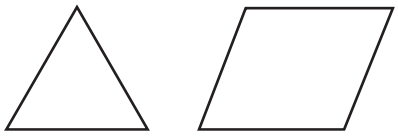

**B**

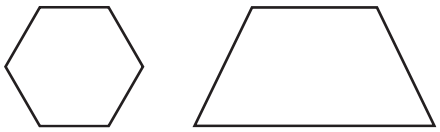

**C**

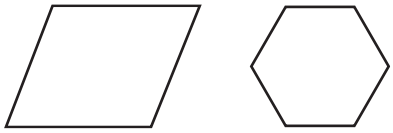

**D**

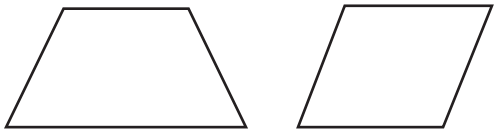

**18** Jonathan writes the number sentence below.

$$37 \times \square = 37$$

What number belongs in the box to make the number sentence correct?

**A** 0

**B** 1

**C** 37

**D** 74

***Go On***



■ **SECURE MATERIAL** ■
**Do not reproduce. Do not discuss contents until end of designated makeup schedule.**

**19** Sam writes the number sentence below.

$$\_\_\_\_ < 486$$

Which number belongs on the line to make the number sentence correct?

**A** 554

**B** 492

**C** 438

**D** 509

**20**

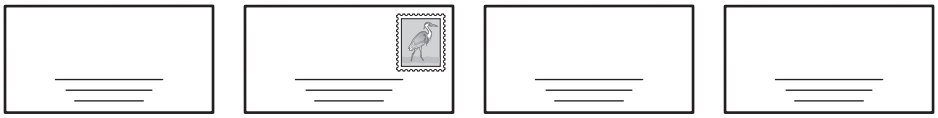

Andrea has placed a stamp on 1 of the 4 envelopes shown below.

On what fraction of the set of 4 envelopes did Andrea place a stamp?

**A** $\frac{1}{5}$

**B** $\frac{1}{4}$

**C** $\frac{1}{3}$

**D** $\frac{1}{2}$

***Go On***

**21**

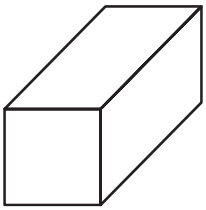

Mr. Northup has the block of wood shown below in his workshop.

Which two figures are faces of the block of wood?

**A** 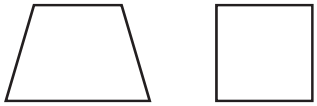

**B** 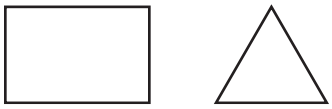

**C** 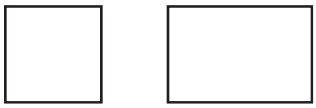

**D** 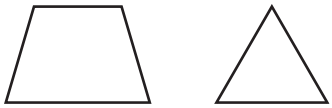

***Go On***



■ **SECURE MATERIAL** ■
**Do not reproduce. Do not discuss contents until end of designated makeup schedule.**

**22**

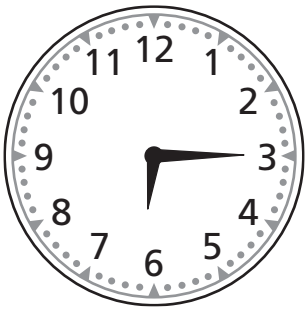

Daniel's piano lesson starts at the time shown on the clock below.

At what time does Daniel's piano lesson begin?

**A** 3:30

**B** 6:15

**C** 6:30

**D** 7:15

**23**

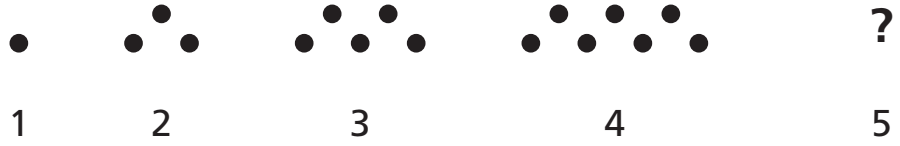

Cory drew the pattern of dots shown below.

How many dots will be in the **fifth** figure in Cory's pattern?

**A** 7

**B** 8

**C** 9

**D** 10

***Go On***

**24** Emily earned 489 points playing a game in class. Marcus earned 655 points, and Kendra earned 614 points playing the same game. Which statement about the number of points earned is correct?

**A** $489 > 614$

**B** $489 > 655$

**C** $614 < 489$

**D** $614 < 655$

**25**

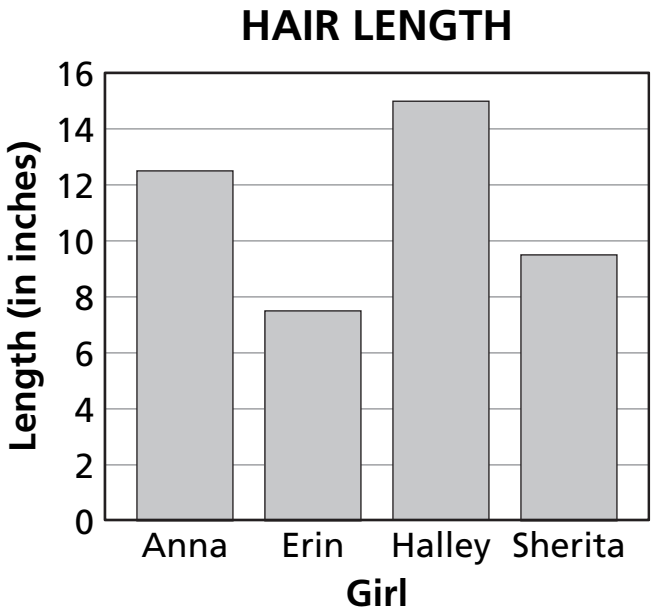

Anna and her friends measured the length of their hair. The bar graph below shows the length, in inches, of each girl's hair.

Which girl's hair is longer than 8 inches, but shorter than 12 inches long?

**A** Anna

**B** Erin

**C** Halley

**D** Sherita

**STOP**



■ SECURE MATERIAL ■
Do not reproduce. Do not discuss contents until end of designated makeup schedule.

# Grade 3

## Mathematics Test

## Book 1

## March 3–7, 2008

The McGraw·Hill Companies