The University of the State of New York

REGENTS HIGH SCHOOL EXAMINATION

INTEGRATED ALGEBRA

Thursday, January 30, 2014 — 9:15 a.m.

SAMPLE RESPONSE SET

Table of Contents

Question 31 2
Question 32 7
Question 33 12
Question 34 16
Question 35 20
Question 36 26
Question 37 32
Question 38 38
Question 39 47

Question 31

31 Express $\frac{\sqrt{84}}{2\sqrt{3}}$ in simplest radical form.

$$\frac{\sqrt{84}}{2\sqrt{3}} = \frac{1}{2}\sqrt{28} = \frac{1}{2}\cdot\sqrt{4}\sqrt{7} = \sqrt{7}$$

Score 2: The student has a complete and correct response.

Question 31

31 Express $\frac{\sqrt{84}}{2\sqrt{3}}$ in simplest radical form.

$\sqrt{84}$

$\sqrt{4}\ \sqrt{21}$

$2\sqrt{21}$

$\frac{2\sqrt{21}}{2\sqrt{3}} = \sqrt{7}$

Score 2: The student has a complete and correct response.

Question 31

31 Express $\frac{\sqrt{84}}{2\sqrt{3}}$ in simplest radical form.

$$\frac{\sqrt{84}}{2\sqrt{3}} = 2\sqrt{28}$$
$$2\sqrt{4}\sqrt{7}$$
$$2(2)\sqrt{7}$$
$$\boxed{4\sqrt{7}}$$

Score 1: The student made one conceptual error by moving the 2 from the denominator to the numerator.

Question 31

31 Express $\frac{\sqrt{84}}{2\sqrt{3}}$ in simplest radical form.

$84 \div 3 = 28$

$\frac{\sqrt{28}}{2}$

2.645751311

Score 1: The student showed appropriate work, but did not express the answer in simplest radical form.

Question 31

31 Express $\frac{\sqrt{84}}{2\sqrt{3}}$ in simplest radical form.

2.645751311

Score 0: The student expressed the answer as a decimal and showed no work.

Question 32

32 The cumulative frequency table below shows the number of minutes 31 students spent text messaging on a weekend.

	Text-Use Interval (minutes)	Cumulative Frequency	
A)	41–50	2	
B)	41–60	5	13
C)	41–70	10	15
D)	41–80	19	9
E)	41–90	31	12

Determine which 10-minute interval contains the median. Justify your choice.

A, A, B, B, B, C, C, C, C, C, D, D, D, D, D, D, D, D, D, D, D, E, E, E, E, E, E, E, E, E, E, E, E, E

Median.

The Answer: 71-80, because when you list all of them out using variables to substitute them, and you cross both sides out evenly until there is only one variable left, You can find letter D only surviving.

Score 2: The student has a complete and correct response.

Question 32

32 The cumulative frequency table below shows the number of minutes 31 students spent text messaging on a weekend.

31 total

Text-Use Interval (minutes)	Cumulative Frequency
41–50	2
41–60	5
41–70	10
41–80	19
41–90	31

2
3
5
9
12

Determine which 10-minute interval contains the median. Justify your choice.

71-80 contains median

because it contains ~~10-14~~ or the middle frequency

~~12-27 frequencies~~

Score 2: The student has a complete and correct response.

Question 32

32

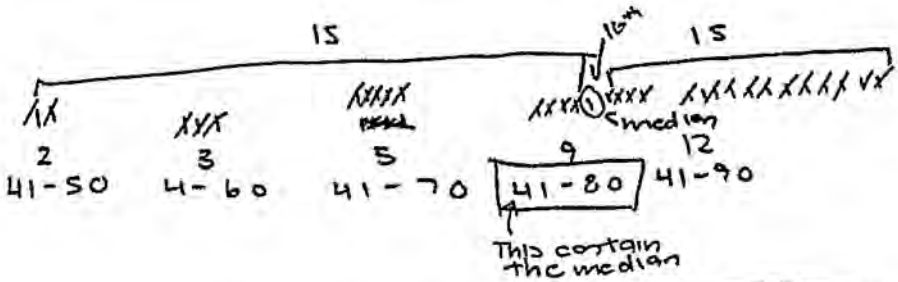

The cumulative frequency table below shows the number of minutes 31 students spent text messaging on a weekend.

Text-Use Interval (minutes)	**Cumulative Frequency**
41–50	2
41–60	5
41–70	10
41–80	19
41–90	31

+3
+5
+9
+12

Determine which 10-minute interval contains the median. Justify your choice.

41-80 contains the median because the 16th number is the median. Since 31 can't divide evenly 16 becomes fifteen number. The interval 41-80 contains the 16th number

Score 1: The student made one conceptual error by stating 41-80.

Question 32

32 The cumulative frequency table below shows the number of minutes 31 students spent text messaging on a weekend.

Text-Use Interval (minutes)	**Cumulative Frequency**
41–50	2 2
41–60	3 5
41–70	7 10
41–80	9 19
41–90	12 31

Determine which 10-minute interval contains the median. Justify your choice.

41-80 minutes has the median. Half of 31 is between 15 and 16, and this interval contains the data that is 15th and 16th in the list.

Score 1: The student made one conceptual error by stating 41-80 instead of 71-80. The student made a computational error in calculating the frequency of the 61-70 interval, but that value is not relevant to the answer.

Question 32

32 The cumulative frequency table below shows the number of minutes 31 students spent text messaging on a weekend.

Text-Use Interval (minutes)	**Cumulative Frequency**
41–50	~~2~~
41–60	~~5~~
41–70	10
41–80	~~19~~
41–90	~~31~~

Determine which 10-minute interval contains the median. Justify your choice.

41-70 minutes which has cumulative frequency of 10 and it's the median because it's the middle number

Score 0: The student made two conceptual errors. The student gave the cumulative interval (41-70) and chose the median of the cumulative frequency instead of the median student.

Question 33

33 Kirsten invested $1000 in an account at an annual interest rate of 3%. She made no deposits or withdrawals on the account for 5 years. The interest was compounded annually. Find the balance in the account, to the *nearest cent*, at the end of 5 years.

$a = 1{,}000(1 + .03)^5$

$1,159.27

Score 2: The student has a complete and correct response.

Question 33

33 Kirsten invested $1000 in an account at an annual interest rate of 3%. She made no deposits or withdrawals on the account for 5 years. The interest was compounded annually. Find the balance in the account, to the *nearest cent*, at the end of 5 years.

1000 * 0.03 = 30

30 * 5 = 150

1150.00

Score 1: The student made a conceptual error by using simple interest. The student found an appropriate answer.

Question 33

33 Kirsten invested $1000 in an account at an annual interest rate of 3%. She made no deposits or withdrawals on the account for 5 years. The interest was compounded annually. Find the balance in the account, to the *nearest cent*, at the end of 5 years.

1 (1,000)(.3) = 1300

2 (1,300)(.3) = 1690

3 (1,690)(.3) = 2197

659.1

4 (2197)(.3) = 2856.1

856.83

5 (2856.1)(.3) = 3712.93

3712.93

Score 1: The student made one conceptual error by using 30%, but found an appropriate answer.

Question 33

33 Kirsten invested $1000 in an account at an annual interest rate of 3%. She made no deposits or withdrawals on the account for 5 years. The interest was compounded annually. Find the balance in the account, to the *nearest cent*, at the end of 5 years.

1,000.00

3% • 5 yrs = 15

10% 1,000 = $10

5% 1,000 = $5

15% 1,000 = $15

$1,015 after five years

Score 0: The student showed a completely incorrect response.

Question 34

34

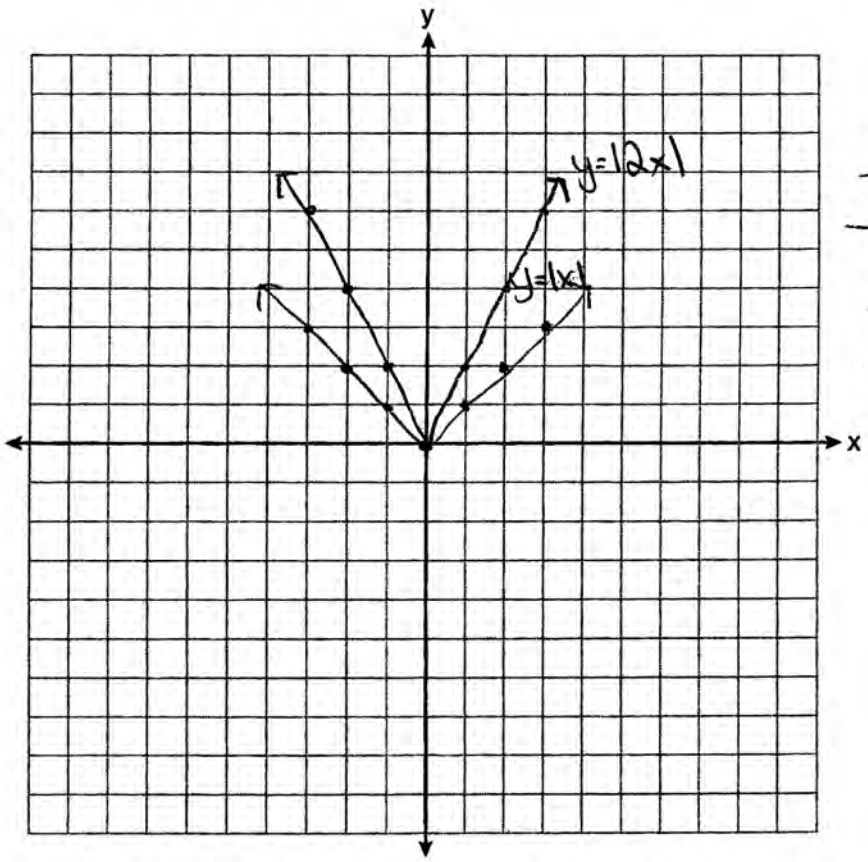

Graph and label the functions $y = |x|$ and $y = |2x|$ on the set of axes below.

$|x|$

x	y
-3	3
-2	2
-1	1
0	0
1	1
2	2
3	3

$|2x|$

x	y
-3	6
-2	4
-1	2
0	0
1	2
2	4
3	6

Explain how increasing the coefficient of x affects the graph of $y = |x|$.

The increasing coefficent makes the function more narrow.

Score 3: The student has a complete and correct response.

Question 34

34

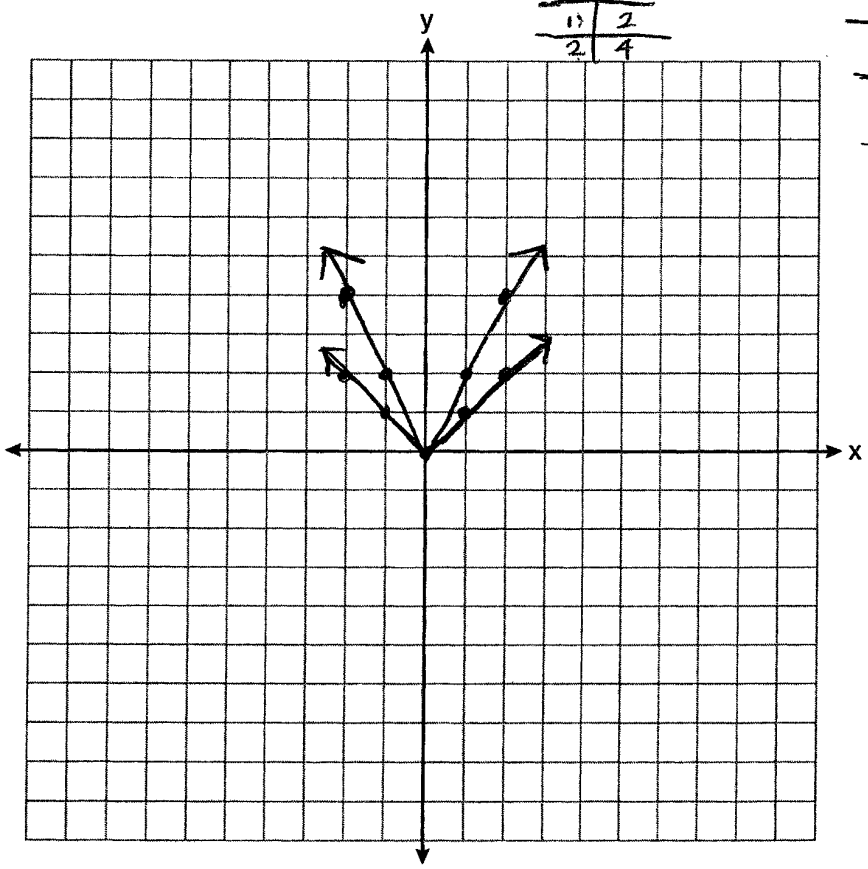

Graph and label the functions $y = |x|$ and $y = |2x|$ on the set of axes below.

$y = |2x|$

y	x
-2	4
-1	2
0	0
1	2
2	4

$y = |x|$

y	x
-1	1
0	0
1	1
2	2

Explain how increasing the coefficient of x affects the graph of $y = |x|$.

Increasing the coefficient makes the result on the graph come out narrower.

Score 2: The student graphed both equations correctly and provided a correct explanation, but did not label either graph.

Question 34

34

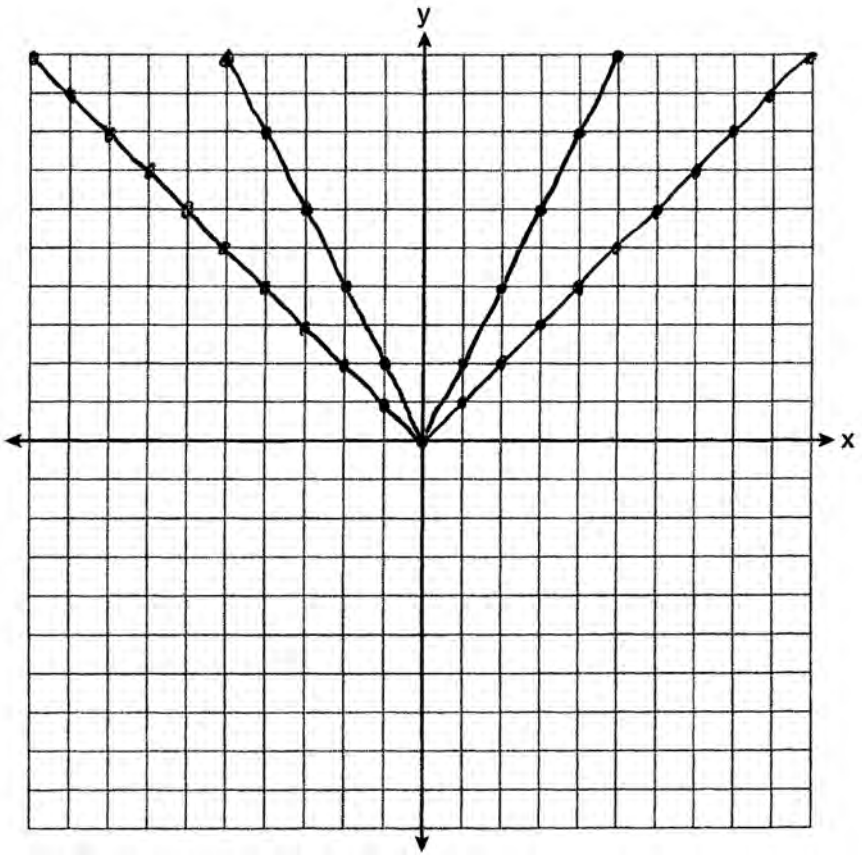

Graph and label the functions $y = |x|$ and $y = |2x|$ on the set of axes below.

Explain how increasing the coefficient of x affects the graph of $y = |x|$.

When the coefficient of x increases, the graph of y=|x| increases as well.

Score 1: The student graphed both equations correctly, but neither graph was labeled. The student provided an insufficient explanation.

Question 34

34

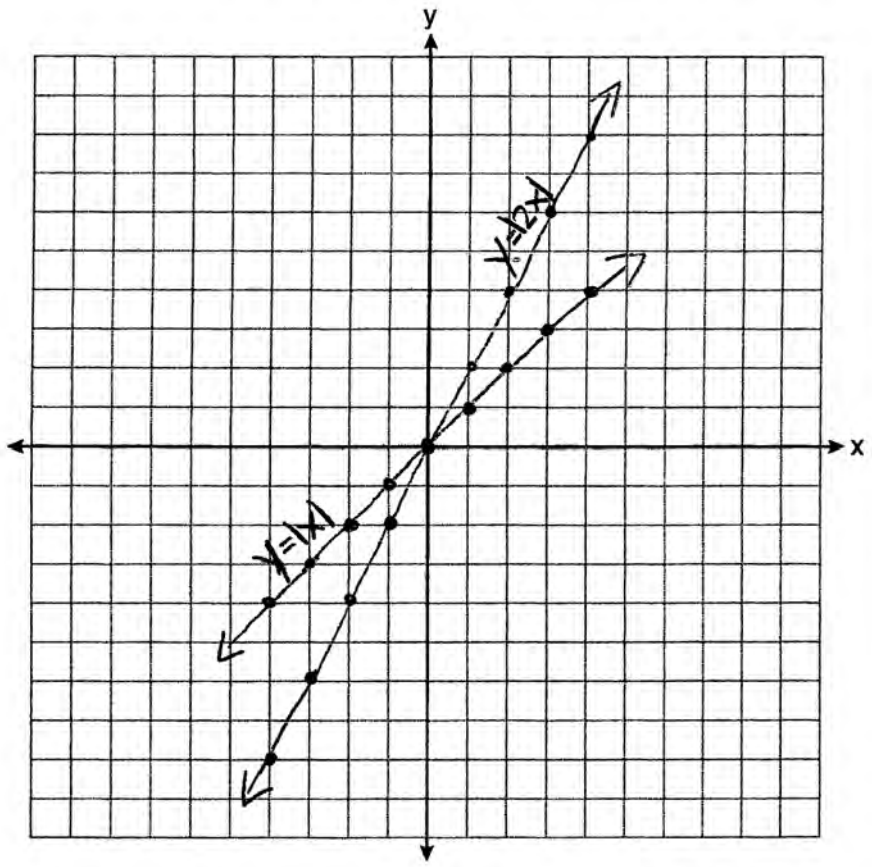

Graph and label the functions $y = |x|$ and $y = |2x|$ on the set of axes below.

Explain how increasing the coefficient of x affects the graph of $y = |x|$.

Score 0: The student made one conceptual error in graphing lines instead of absolute value functions. The student appropriately labeled the graphs. The student provided no explanation.

Question 35

35

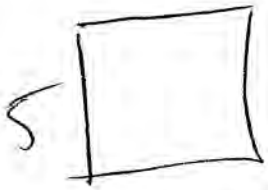

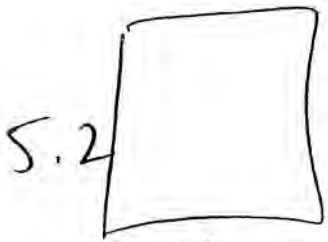

Terry estimated the length of the edge of a cube to be 5 cm. The actual length of the side is 5.2 cm. Find the relative error of the surface area of the cube, to the *nearest thousandth.*

$SA = 6(5^2)$

150

$6(5.2)^2$

162.24

$$\begin{array}{r} 162.24 \\ -150 \\ \hline 12.24 \end{array}$$

$$\frac{12.24}{162.24} = .075444 \rightarrow .075$$

Score 3: The student has a complete and correct response.

Question 35

35

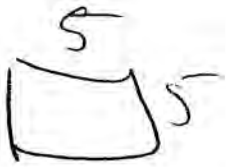

Terry estimated the length of the edge of a cube to be 5 cm. The actual length of the side is 5.2 cm. Find the relative error of the surface area of the cube, to the *nearest thousandth.*

$5 \times 5 = 25$

$\times 6$

$SA = 150$

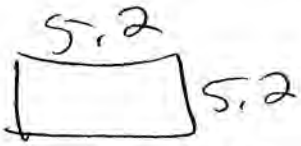

$5.2 \times 5.2 = 27.04$

$\times 6$

162.24

$$\frac{\text{Act.} - \text{est.}}{\text{Act.}}$$

$$\frac{162.24 - 150}{162.24}$$

Score 2: The student showed correct work to find the expression, but did not find the relative error.

Question 35

35 Terry estimated the length of the edge of a cube to be 5 cm. The actual length of the side is 5.2 cm. Find the relative error of the surface area of the cube, to the *nearest thousandth.*

$5 \cdot 5 \cdot 6 = 150$

$5.2 \cdot 5.2 \cdot 6 = 162.24$

$\frac{162 - 150}{162}$ .074

Score 2: The student found the correct surface areas, but inappropriately rounded 162.24 to 162 before calculating the relative error.

Question 35

35 Terry estimated the length of the edge of a cube to be 5 cm. The actual length of the side is 5.2 cm. Find the relative error of the surface area of the cube, to the *nearest thousandth.*

$SA = 2(5.2)(5.2) + 2(5.2)(5.2) + 2(5.2)(5.2)$

$SA = 162.240$

$SA = 2(5)(5) + 2(5)(5) + 2(5)(5)$

$SA = 150.000$

$SA = \frac{162.240}{150.000}$

$SA = 1.085$

Score 1: The student showed correct work to find 162.24 and 150, but found the relative error incorrectly.

Question 35

35 Terry estimated the length of the edge of a cube to be 5 cm. The actual length of the side is 5.2 cm. Find the relative error of the surface area of the cube, to the *nearest thousandth.*

$5^3 = 125$

$5.2^3 = 140.608$

$$\frac{15.608}{140.608}$$

.111

Score 1: The student made a conceptual error by calculating volume instead of surface area, but gave an appropriate answer.

Question 35

35 Terry estimated the length of the edge of a cube to be 5 cm. The actual length of the side is 5.2 cm. Find the relative error of the surface area of the cube, to the *nearest thousandth.*

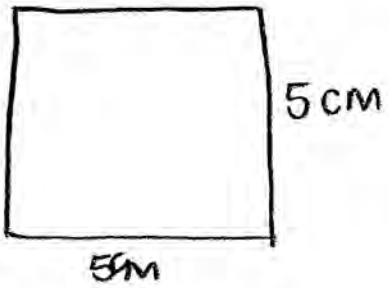

Terry's cube:

actual cube:

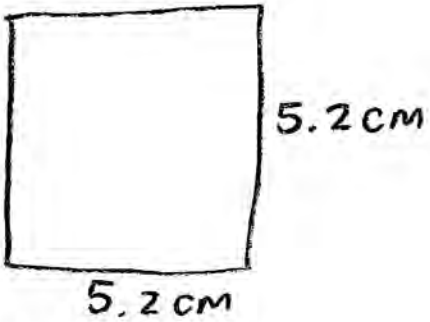

A = 5 · 5
A = 25cm

A = 5.2 · 5.2
A = 27.04

27.04
− 25
2.04

The relative error of the surface area of the cube to the nearest tenth is 2.04.

Score 0: The student made two conceptual errors.

Question 36

36

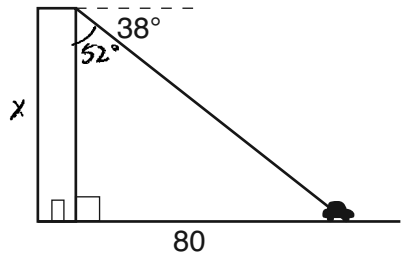

From the top of an apartment building, the angle of depression to a car parked on the street below is 38 degrees, as shown in the diagram below. The car is parked 80 feet from the base of the building. Find the height of the building, to the *nearest tenth of a foot*.

$$\begin{array}{r} 90^\circ \\ -\,38^\circ \\ \hline 52^\circ \end{array}$$

$$\tan = \frac{\text{opposite}}{\text{adjacent}}$$

$$\tan 52^\circ = \frac{80}{x}$$

$$\frac{x \tan 52^\circ}{\tan 52^\circ} = \frac{80}{\tan 52^\circ}$$

$$x \approx 62.5 \text{ ft}$$

Score 3: The student has a complete and correct response.

Question 36

36

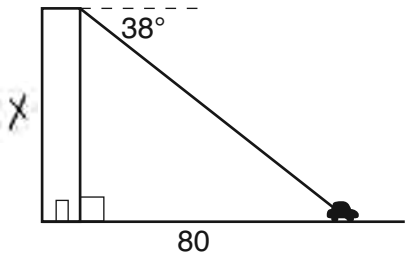

From the top of an apartment building, the angle of depression to a car parked on the street below is 38 degrees, as shown in the diagram below. The car is parked 80 feet from the base of the building. Find the height of the building, to the *nearest tenth of a foot*.

$\tan 38 = \frac{x}{80}$

$80 \tan 38 = x$

$\boxed{x = 62.5 \text{ ft}}$

Score 3: The student has a complete and correct response.

Question 36

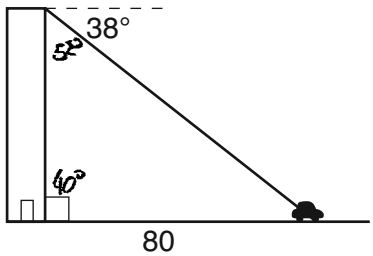

36 From the top of an apartment building, the angle of depression to a car parked on the street below is 38 degrees, as shown in the diagram below. The car is parked 80 feet from the base of the building. Find the height of the building, to the *nearest tenth of a foot*.

$40 - 38$

$\tan 52 = \frac{80}{x}$

$(x)(1.3) = \frac{80}{x}(x)$

$\frac{1.3x}{1.3} = \frac{80}{1.3}$

$x = 61.5\text{ft}$

Score 2: The student made one rounding error by using 1.3 for tan 52° instead of 1.279941632. The rounding should be done at the final step, not in the first step.

Question 36

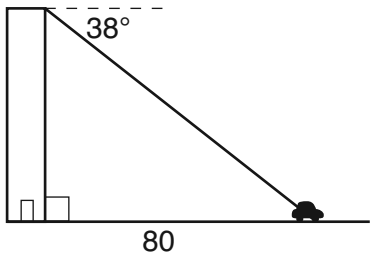

36 From the top of an apartment building, the angle of depression to a car parked on the street below is 38 degrees, as shown in the diagram below. The car is parked 80 feet from the base of the building. Find the height of the building, to the *nearest tenth of a foot*.

$\tan 38 = \frac{x}{80}$

$80 \tan 38 = x$

$24.8 = x$

Score 2: The student wrote the correct tangent ratio, but used radian mode instead of degree mode.

Question 36

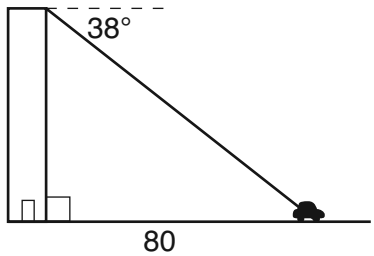

36 From the top of an apartment building, the angle of depression to a car parked on the street below is 38 degrees, as shown in the diagram below. The car is parked 80 feet from the base of the building. Find the height of the building, to the *nearest tenth of a foot*.

$$\frac{\tan 38^\circ}{1} = \frac{80}{x}$$

$$\frac{80}{\tan 38^\circ} = \frac{\tan 38^\circ}{\tan 38^\circ} x$$

$$x = 102.3953306$$

$$x = 102.4 \text{ ft}$$

Score 1: The student showed appropriate work, but made one conceptual error by using an incorrect trigonometric equation.

Question 36

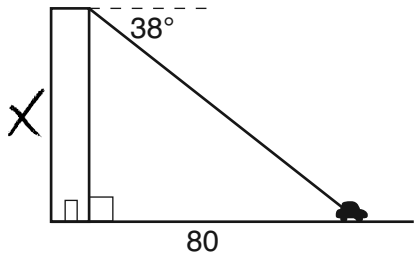

36 From the top of an apartment building, the angle of depression to a car parked on the street below is 38 degrees, as shown in the diagram below. The car is parked 80 feet from the base of the building. Find the height of the building, to the *nearest tenth of a foot*.

$$\frac{38}{80} = X$$

$$.475 = X$$

Score 0: The student gave a completely incorrect response.

Question 37

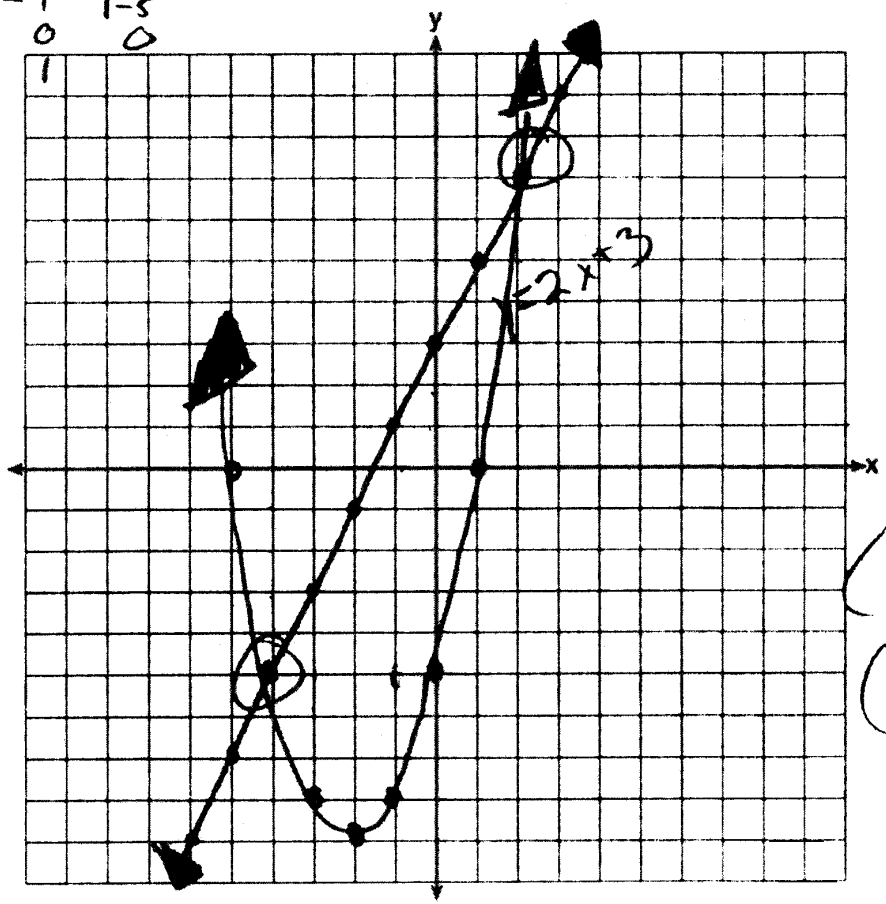

37 On the set of axes below, solve the following system of equations graphically for all values of x and y. State the coordinates of all the solutions.

$$y = x^2 + 4x - 5$$
$$y = 2x + 3$$

X	Y
-5	0
-4	-5
-3	-8
-2	-9
-1	-8
0	-5
1	0

(-4,-5)
(2,7)

Score 4: The student has a complete and correct response.

Question 37

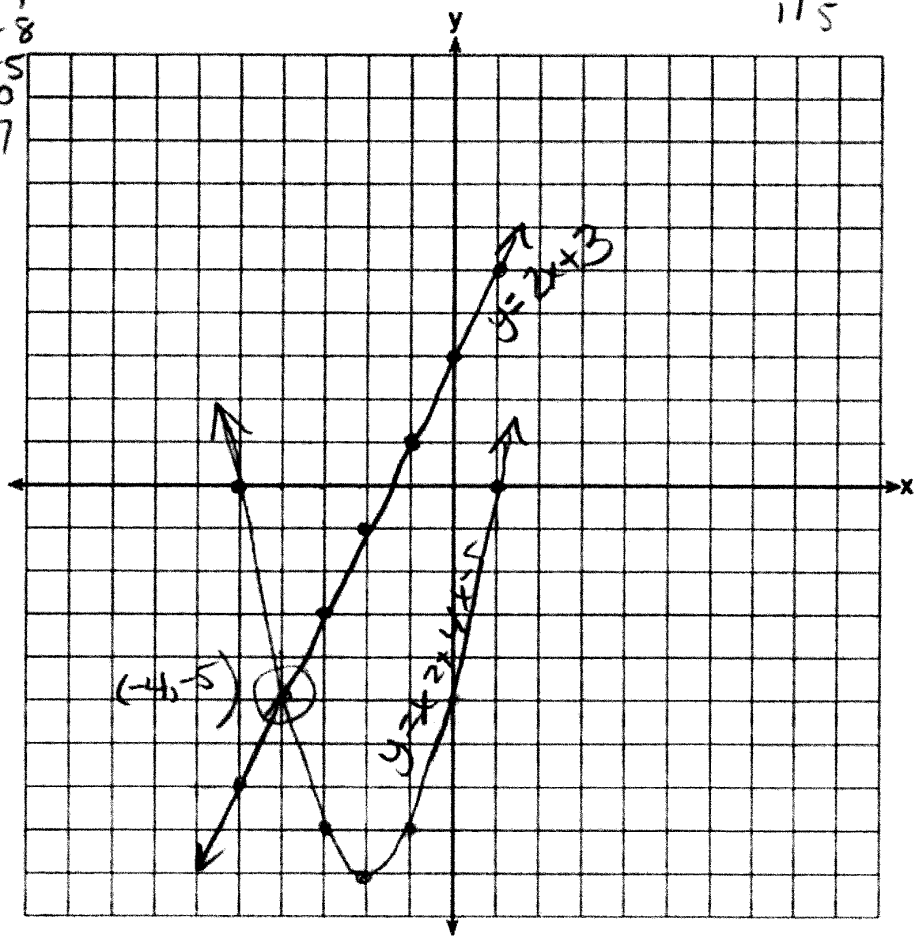

37 On the set of axes below, solve the following system of equations graphically for all values of x and y. State the coordinates of all the solutions.

$$y = x^2 + 4x - 5$$
$$y = 2x + 3$$

$y = x^2 + 4x - 5$

x	y
-4	-5
-3	-8
-2	-9
-1	-8
0	-5
1	0
2	7

$y = 2x + 3$

x	y
-4	-5
-3	-3
-2	-1
-1	1
0	3
1	5

(-4, -5)

Score 3: The student graphed both equations correctly, but stated only one point.

Question 37

37

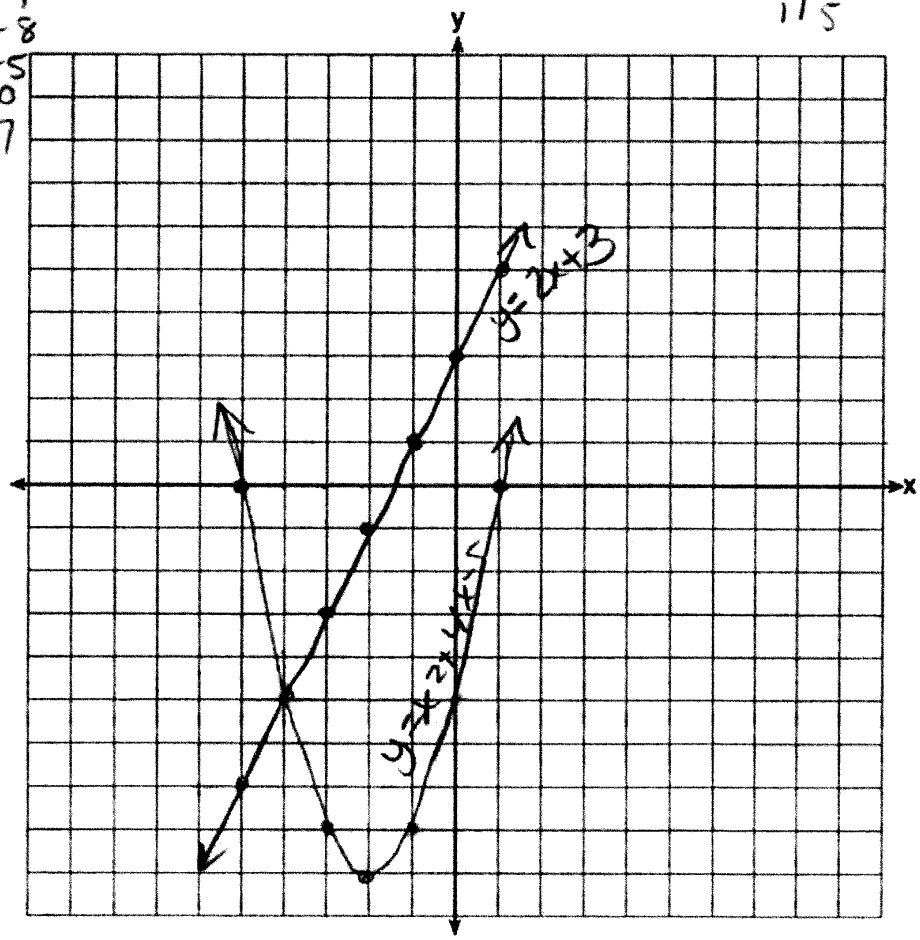

On the set of axes below, solve the following system of equations graphically for all values of x and y. State the coordinates of all the solutions.

$$y = x^2 + 4x - 5$$
$$y = 2x + 3$$

$y = x^2 + 4x - 5$

X	y
-5	-5
-4	-8
-3	-9
-2	-8
-1	-5
0	0
1	7
2	

$y = 2x + 3$

x	y
-4	-5
-3	-3
-2	-1
-1	1
0	3
1	5

Score 2: The student graphed both equations correctly, but stated neither point.

Question 37

37

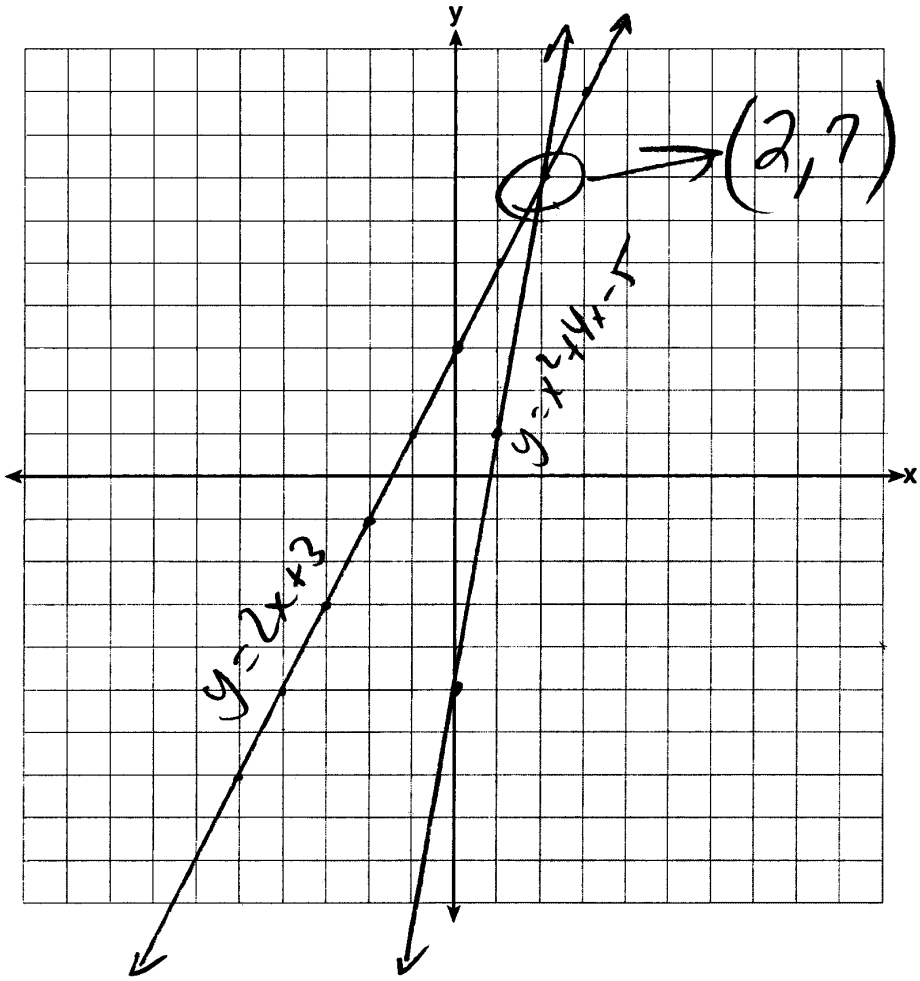

On the set of axes below, solve the following system of equations graphically for all values of x and y. State the coordinates of all the solutions.

$$y = x^2 + 4x - 5$$
$$y = 2x + 3$$

Score 2: The student made a conceptual error by graphing a line instead of a parabola, but stated an appropriate solution.

Question 37

37

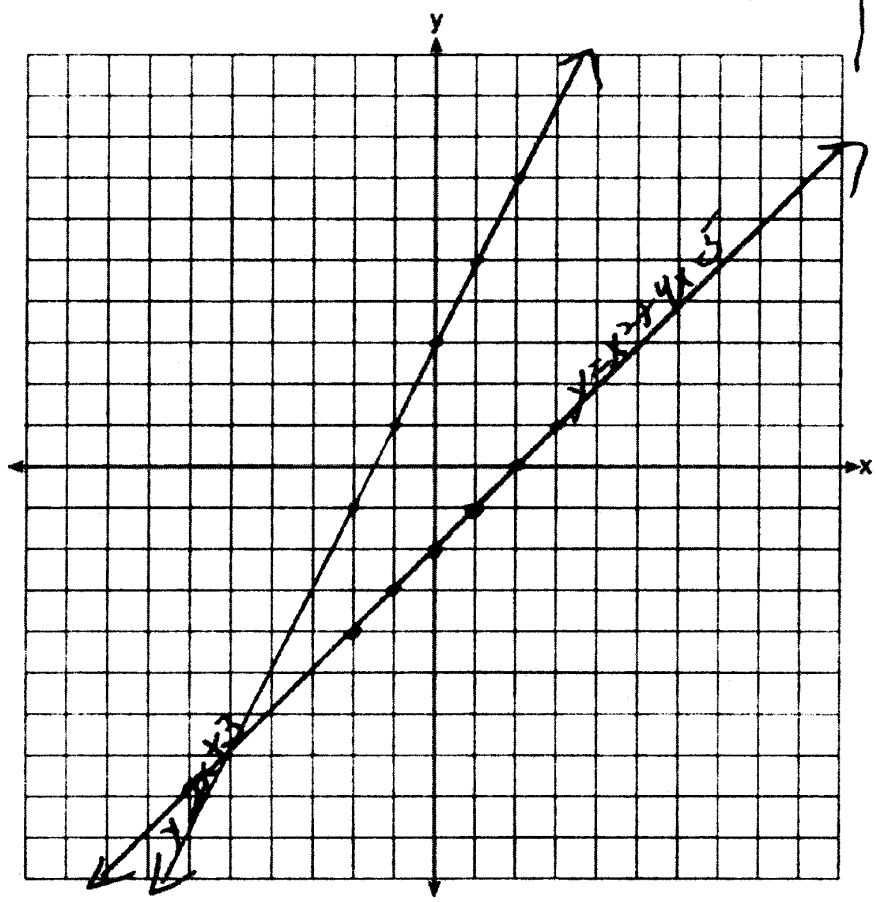

On the set of axes below, solve the following system of equations graphically for all values of x and y. State the coordinates of all the solutions.

$$y = x^2 + 4x - 5$$
$$y = 2x + 3$$

$1(x^2 + 4x - 5)$

$x^2(-5)$

$(x^2 - x)(-5x - 5)$

$x \quad 5$

$(x-1)(x-1)$

$y = x^2 - 2$

Score 1: The student graphed $y = 2x + 3$ correctly, but showed no further correct work.

Question 37

37

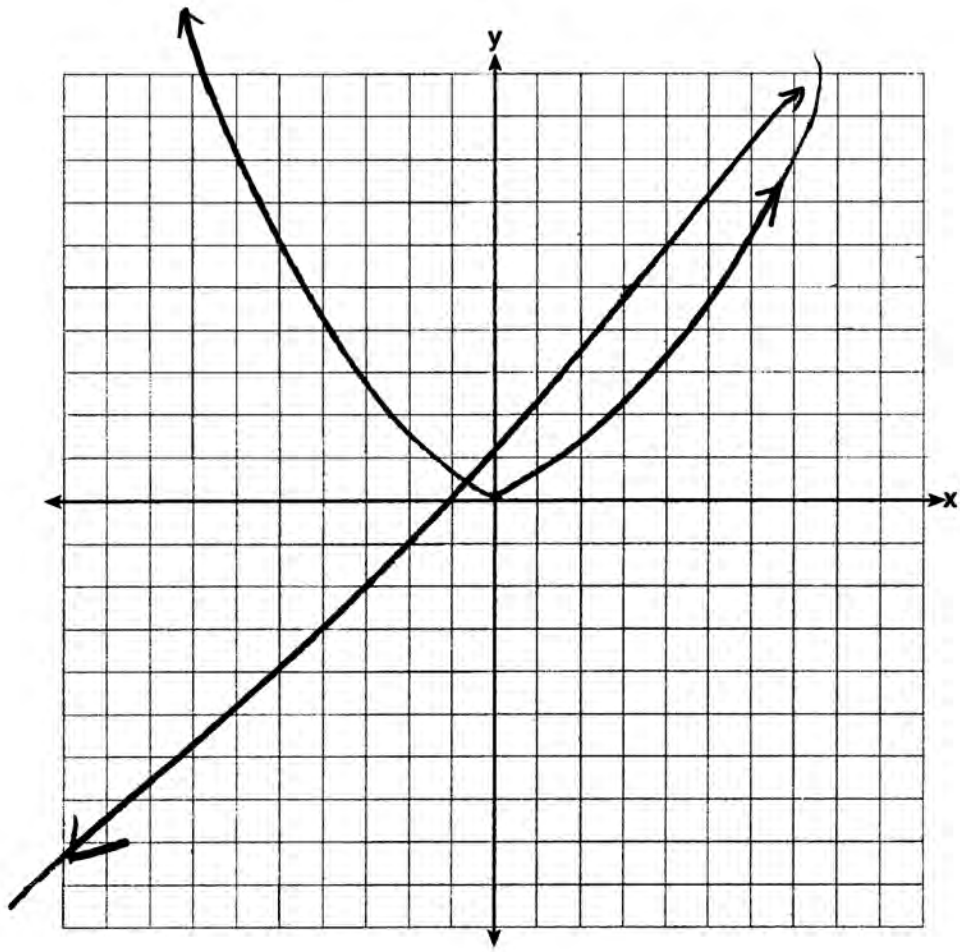

On the set of axes below, solve the following system of equations graphically for all values of x and y. State the coordinates of all the solutions.

$$y = x^2 + 4x - 5$$
$$y = 2x + 3$$

Score 0: The student showed completely incorrect work.

Question 38

38 Solve algebraically for all values of x: $\frac{3}{x+5} = \frac{2x}{x^2-8}$

$3(x^2-8) = 2x(x+5)$

$3x^2 - 24 = 2x^2 + 10x$

$-2x^2 \qquad -2x^2$

$x^2 - 24 = 10x$

$-10x \qquad -10x$

$x^2 - 10x - 24 = 0$

$(x-12)(x+2)$

$x = 12 \quad x = -2$

Score 4: The student has a complete and correct response.

Question 38

38 Solve algebraically for all values of x: $\frac{3}{x+5} = \frac{2x}{x^2-8}$

$$3(x^2-8) = 2x(x+5)$$

$$3x^2 - 24 = 2x^2 + 10x$$

$$-2x^2 \qquad -2x^2$$

$$x^2 - 24 = 10x$$

$$-10x \quad -10x$$

$$x^2 - 24 - 10x = 0$$

$$(x-12)(x+2)$$

$$\boxed{x=12} \quad \boxed{x=2}$$

Score 3: The student made one computational error.

Question 38

38 Solve algebraically for all values of x: $\frac{3}{x+5} = \frac{2x}{x^2-8}$

$3(x^2-8) = 2x(x+5)$

$3x^2 - 24 = 2x^2 + 10x$

$-2x^2 \qquad -2x^2$

$1x^2 - 24 = 10x$

$1x^2 - 10x - 24 = 0$

-24

$-6 \quad -4$

-10

$(x+6)(x-4) = 0$

$x + 6 = 0$

$-6 \quad -6$

$x = -6$

$x - 4 = 0$

$+4 \quad +4$

$x = 4$

Score 3: The student made one factoring error.

Question 38

38 Solve algebraically for all values of x: $\cancel{\frac{3}{x+5} = \frac{2x}{x^2-8}}$

$3x^2 - 24 = 2x^2 + 10x$

$9x - 24 = 4x + 10x$

$\cancel{9x} - 24 = 14x$

$\underline{-9x} \qquad \underline{-9x}$

$\frac{-24}{5} = \frac{\cancel{5}x}{\cancel{5}}$

$\boxed{-4.8 = x}$

Score 2: The student made one conceptual error ($3x^2 \rightarrow 9x$, $2x^2 \rightarrow 4x$), but followed through and correctly solved $9x - 24 = 4x + 10x$ for an appropriate answer.

Question 38

38 Solve algebraically for all values of x: $\frac{3}{x+5} = \frac{2x}{x^2-8}$

graphed

$y_1 = \frac{3}{x+5}$

$y_2 = \frac{2x}{x^2-8}$

window

xMin = -20

xMax = 20

zoom fit

calculated both intersections

$x = 12$ $x = -2$

Score 2: The student found both 12 and −2, but used a method other than algebraic.

Question 38

38 Solve algebraically for all values of x: $\frac{3}{x+5} = \frac{2x}{x^2-8}$

$3(x^2-8) = 2x(x+5)$

$3x^2 - 24 = 2x^2 + 10x$

$+2x^2 \qquad +2x^2$

$5x^2 - 24 = 10x$

$-10x \qquad -10x$

$5x^2 - 34x = 0$

$x(5x - 34) = 0$

$x = 0$

$5x - 34 = 0$

$\frac{5x}{5} = \frac{34}{5}$

$x = 6.8$

Score 1: The student made one computational error (adds $2x^2$) and one conceptual error ($-24 + -10x = -34x$), but stated appropriate values.

Question 38

38 Solve algebraically for all values of x: $\frac{3}{x+5} = \frac{2x}{x^2-8}$

$2x(x+5) \quad 3(x^2-8)$

$2x^2+5 = 3x^2-8$

$-2x^2 \quad -2x^2$

$5 = x^2-8$

$8+ \quad +8$

$\sqrt{13} = \sqrt{x^2}$

$x = \sqrt{3}$

Score 1: The student made one conceptual error by using distribution incorrectly and one computational error by not writing $\pm\sqrt{13}$.

Question 38

38 Solve algebraically for all values of x: $\frac{3}{x+5} = \frac{2x}{x^2-8}$

$$\cancel{\frac{3}{x+5} = \frac{2x}{x^2-8}}$$

$$\frac{3x^2-24}{2x^2+10x}$$

Score 0: The student cross-multiplied, but expressed the result as a quotient, not an equation. The student showed no further work.

Question 38

38 Solve algebraically for all values of x: $\frac{3}{x+5} = \frac{2x}{x^2-8}$

$$\cancel{2x^2} + 5 = 3x^2 - 24$$
$$-2x^2 \qquad -2x^2$$

$$5 = x^2 - 24$$
$$+24 \qquad \cancel{+24}$$

$$\frac{29}{2} = \frac{x^2}{2}$$

Score 0: The student made two conceptual errors. The student did not distribute correctly and solved $x^2 = 29$ by dividing by 2.

Question 39

39

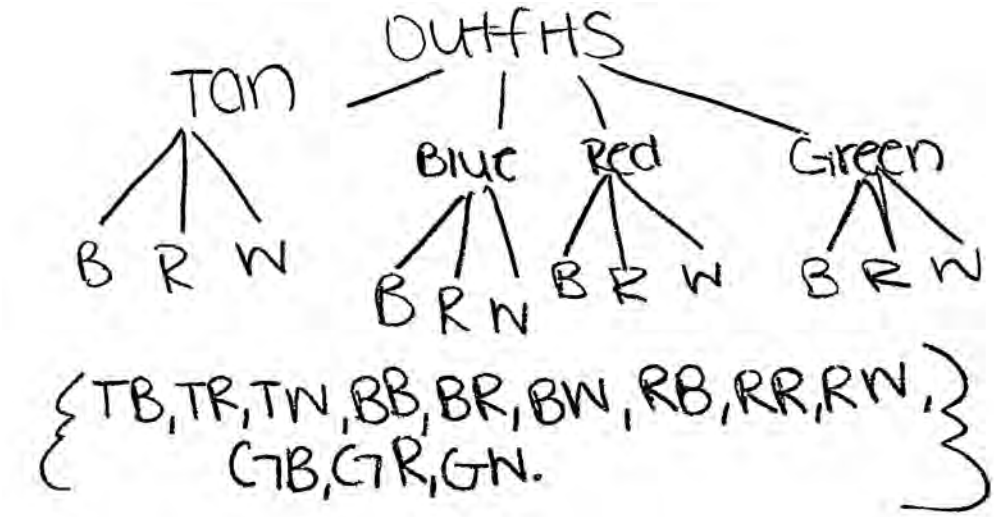

Doug has four baseball caps: one tan, one blue, one red, and one green. He also has three jackets: one blue, one red, and one white. Draw a tree diagram or list a sample space to show all possible outfits consisting of one baseball cap and one jacket.

Find the number of Doug's outfits that consist of a cap and a jacket that are different colors.

10 outfits.

On Spirit Day, Doug wants to wear either green or white, his school's colors. Find the number of his outfits from which he can choose.

6 outfits.

Score 4: The student has a complete and correct response.

Question 39

39 Doug has four baseball caps: one tan, one blue, one red, and one green. He also has three jackets: one blue, one red, and one white. Draw a tree diagram or list a sample space to show all possible outfits consisting of one baseball cap and one jacket.

hat color	jacket color		
tan	white	tan	blue
red	red	tan	red
blue	blue		
green	white		
blue	white		
red	white		
blue	red		
red	blue		
green	red		
green	blue		

Find the number of Doug's outfits that consist of a cap and a jacket that are different colors.

$\frac{10}{12}$

On Spirit Day, Doug wants to wear either green or white, his school's colors. Find the number of his outfits from which he can choose.

$\frac{6}{12}$

Score 3: The student showed a correct sample space, but $\frac{10}{12}$ and $\frac{6}{12}$ are given instead of 10 and 6.

Question 39

39

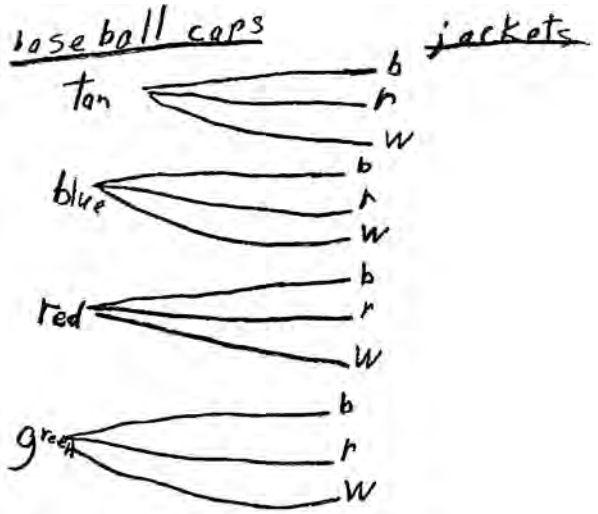

Doug has four baseball caps: one tan, one blue, one red, and one green. He also has three jackets: one blue, one red, and one white. Draw a tree diagram or list a sample space to show all possible outfits consisting of one baseball cap and one jacket.

Find the number of Doug's outfits that consist of a cap and a jacket that are different colors.

11

On Spirit Day, Doug wants to wear either green or white, his school's colors. Find the number of his outfits from which he can choose.

6

g,b
g,r
g,w
r,w
b,w
t,w

Score 3: The student drew a correct tree diagram, but only 6 is stated correctly.

Question 39

39

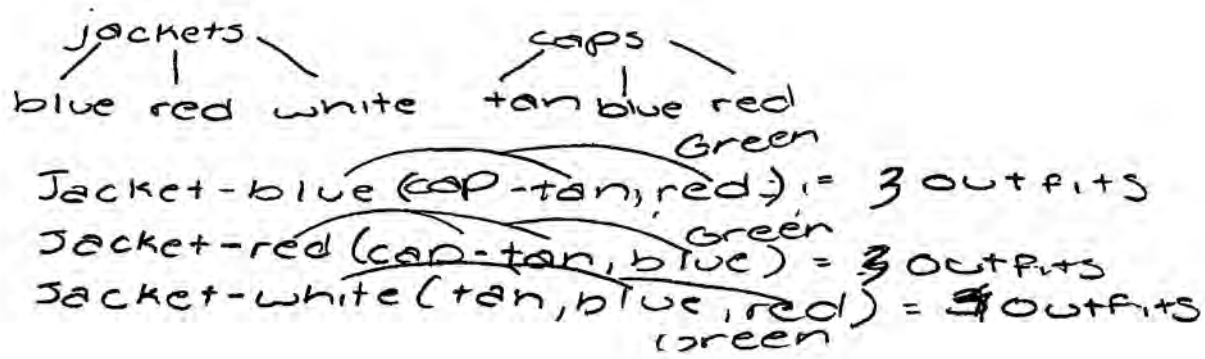

Doug has four baseball caps: one tan, one blue, one red, and one green. He also has three jackets: one blue, one red, and one white. Draw a tree diagram or list a sample space to show all possible outfits consisting of one baseball cap and one jacket.

Find the number of Doug's outfits that consist of a cap and a jacket that are different colors.

10 outfits

On Spirit Day, Doug wants to wear either green or white, his school's colors. Find the number of his outfits from which he can choose.

Score 2: The student drew a partially correct tree diagram and only 10 is stated correctly.

Question 39

39

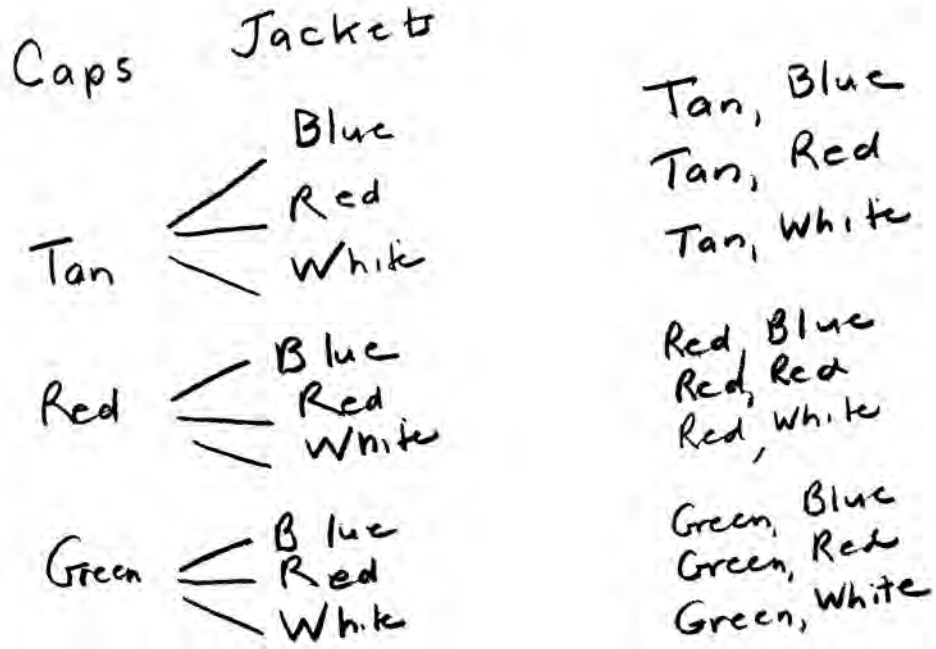

Doug has four baseball caps: one tan, one blue, one red, and one green. He also has three jackets: one blue, one red, and one white. Draw a tree diagram or list a sample space to show all possible outfits consisting of one baseball cap and one jacket.

Find the number of Doug's outfits that consist of a cap and a jacket that are different colors.

9 outfits

On Spirit Day, Doug wants to wear either green or white, his school's colors. Find the number of his outfits from which he can choose.

3 outfits

Score 1: The student drew a partially correct tree diagram. The student showed no further correct work.

Question 39

39

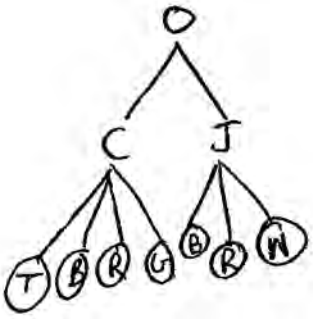

Doug has four baseball caps: one tan, one blue, one red, and one green. He also has three jackets: one blue, one red, and one white. Draw a tree diagram or list a sample space to show all possible outfits consisting of one baseball cap and one jacket.

Find the number of Doug's outfits that consist of a cap and a jacket that are different colors.

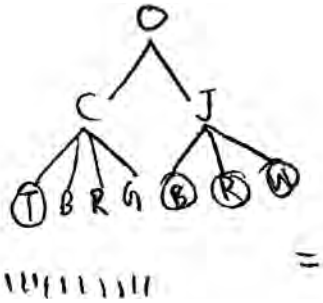

= 10 doug's outfits

On Spirit Day, Doug wants to wear either green or white, his school's colors. Find the number of his outfits from which he can choose.

Score 0: The student drew an incorrect tree diagram, and gave one correct response based on an obviously incorrect procedure.